وزارة التربية
الإدارة العامة لمنطقة الأحمدي التعليمية
مدرسة هدية الابتدائية بنين

هدية
نحو الإبداع و التميز

WWW.KweduFiles.Com

• الوحدة (٣)

للصف الأول

إعداد المعلمة
• أ. حميدة الشمري

إشراف رئيسة القسم
• أ. شيمه المطيري

• مقارنة الأعداد

WWW.KweduFiles.Com

بند (٣-١)

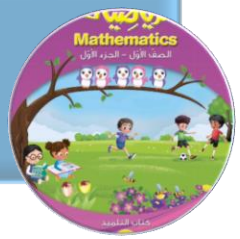

صل لتقارن بين العددين بوضع < أو > أو =

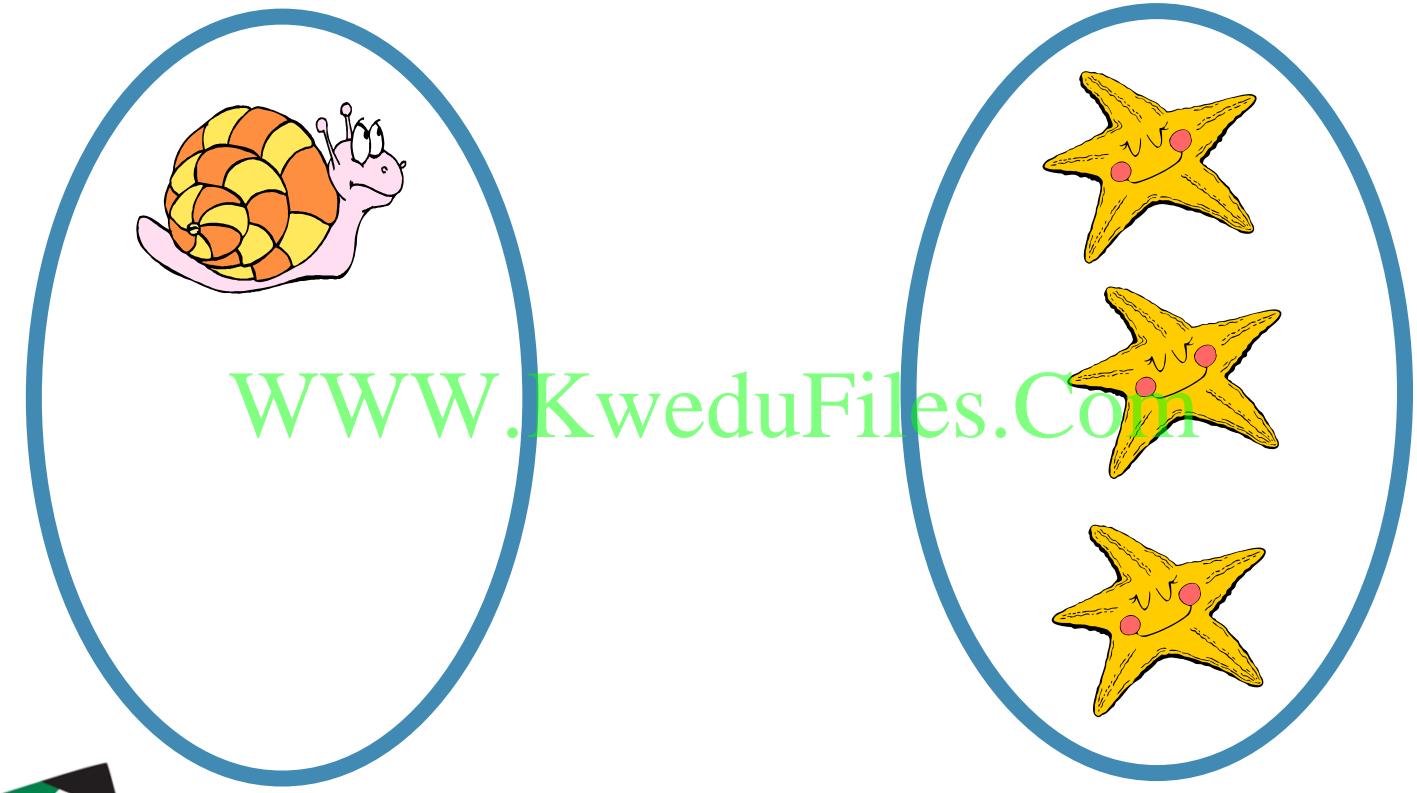

WWW.KweduFiles.Com

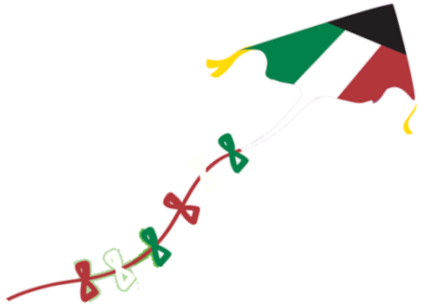

١ ○ ٣

صل لتقارن بين العددين بوضع < أو > أو =

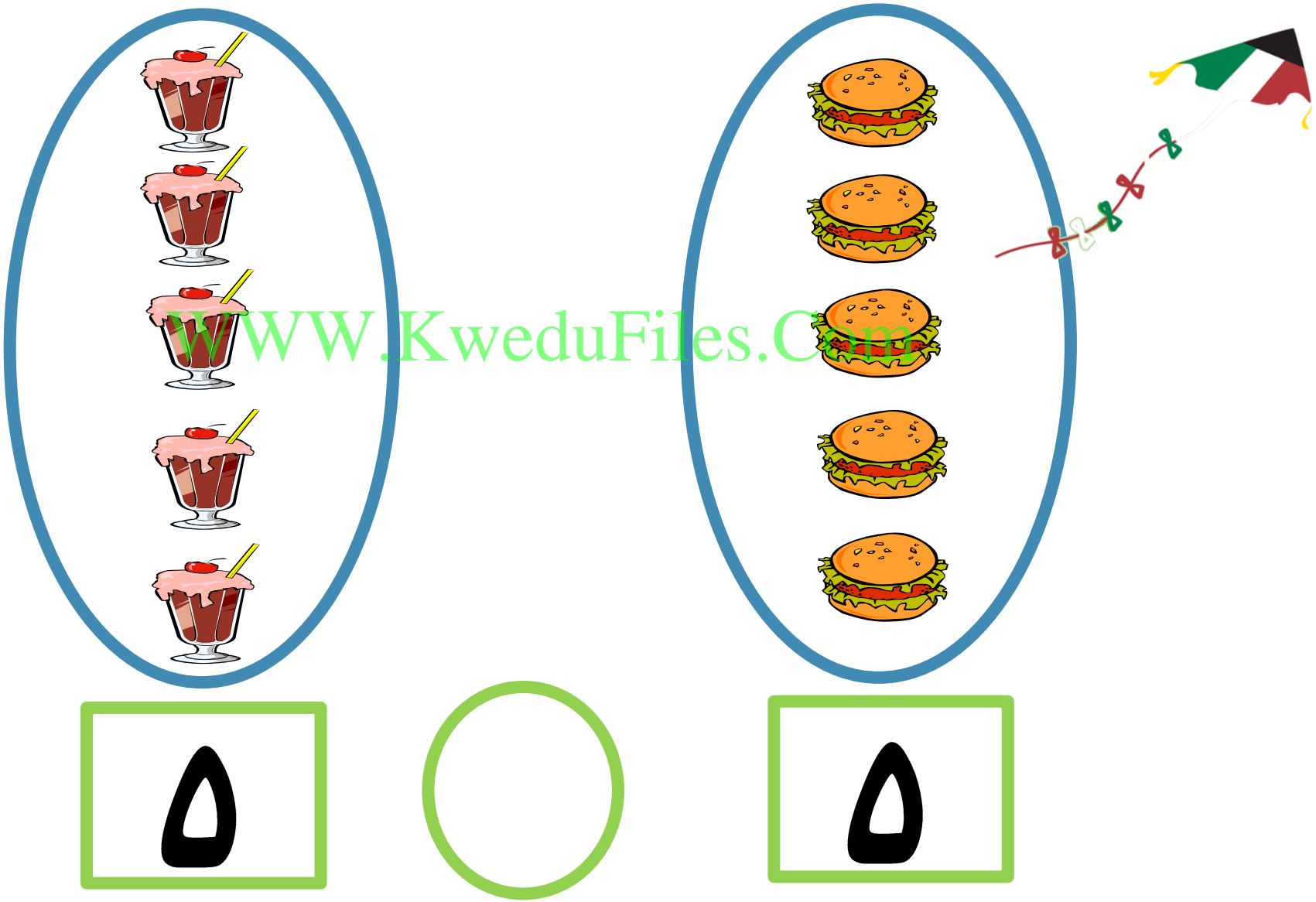

WWW.KweduFiles.Com

صل لتقارن بين العددين بوضع < أو > أو =

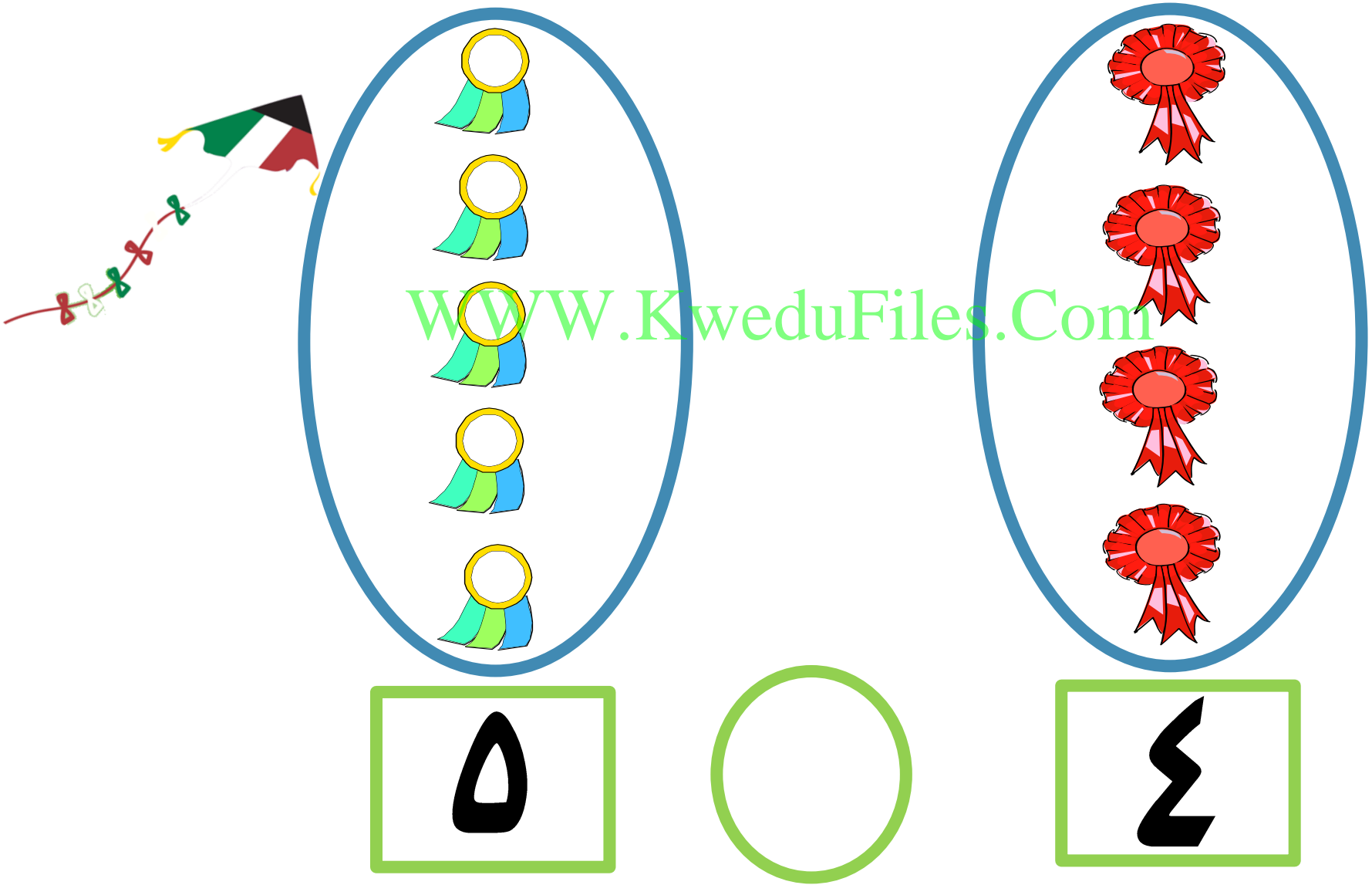

WWW.KweduFiles.Com

صل لتقارن بين العددين بوضع < أو > أو =

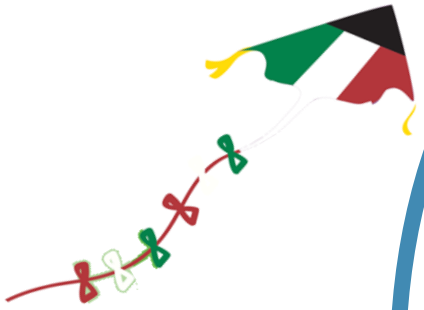

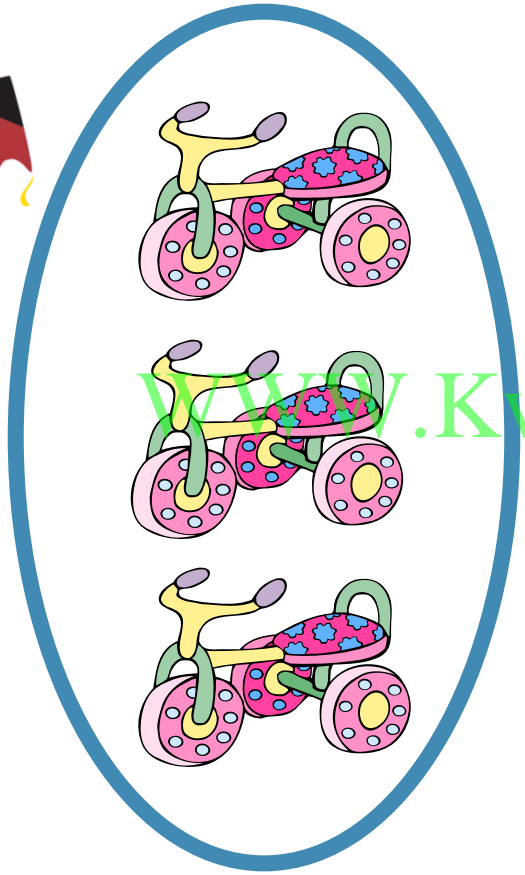

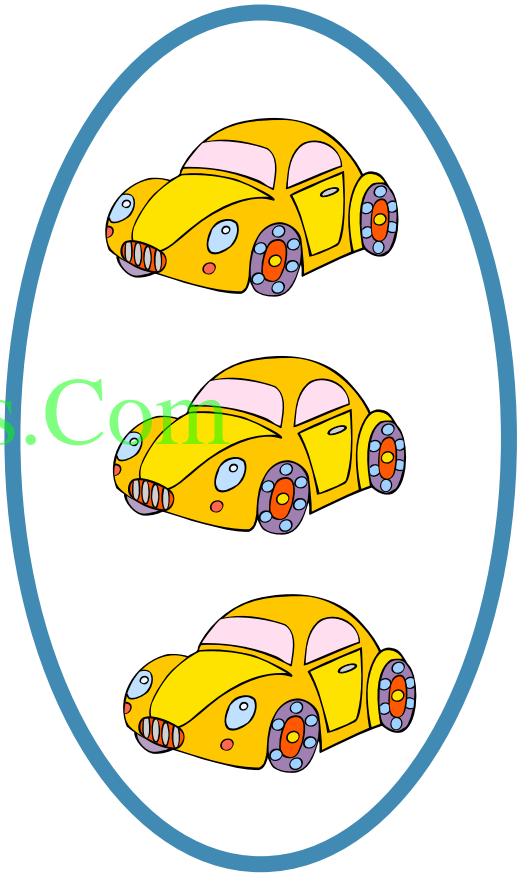

WWW.KweduFiles.Com

٣ ○ ٣

أكمل لتحصل على عبارة صحيحة

٢ < □

٢ > □

٤ > □

٤ = □

WWW.KweduFiles.Com

ارسم عناصر المجموعة الأخرى لتحقق العلاقة

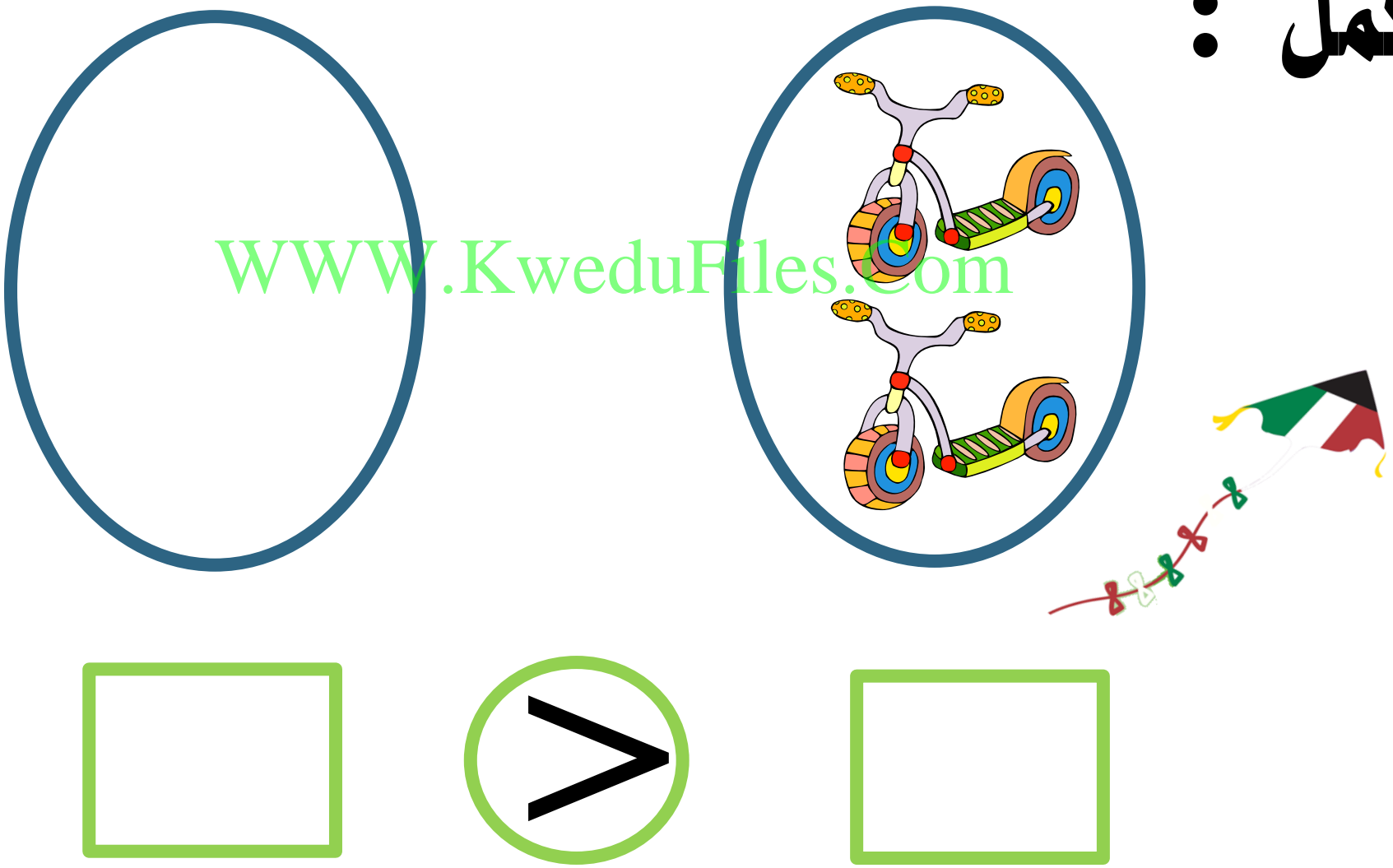

أكمل :

ارسم عناصر المجموعة الأخرى لتحقق العلاقة

أكمل :

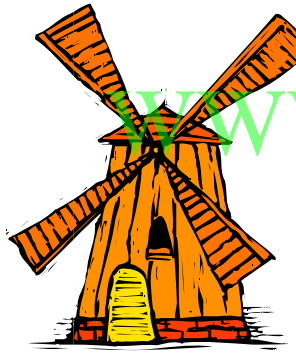

WWW.KweduFiles.Com

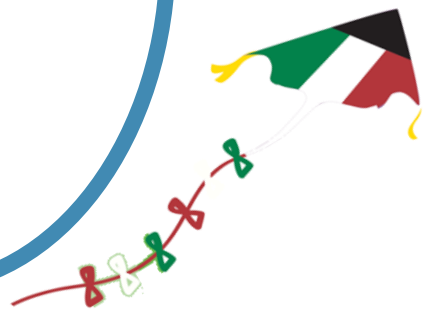

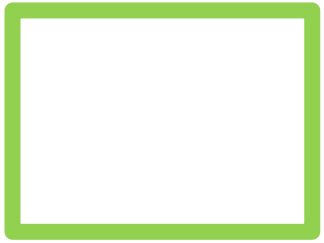

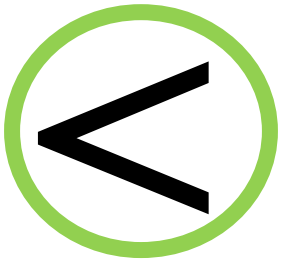

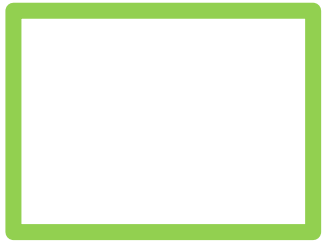

ارسم عناصر المجموعة الأخرى لتحقق العلاقة

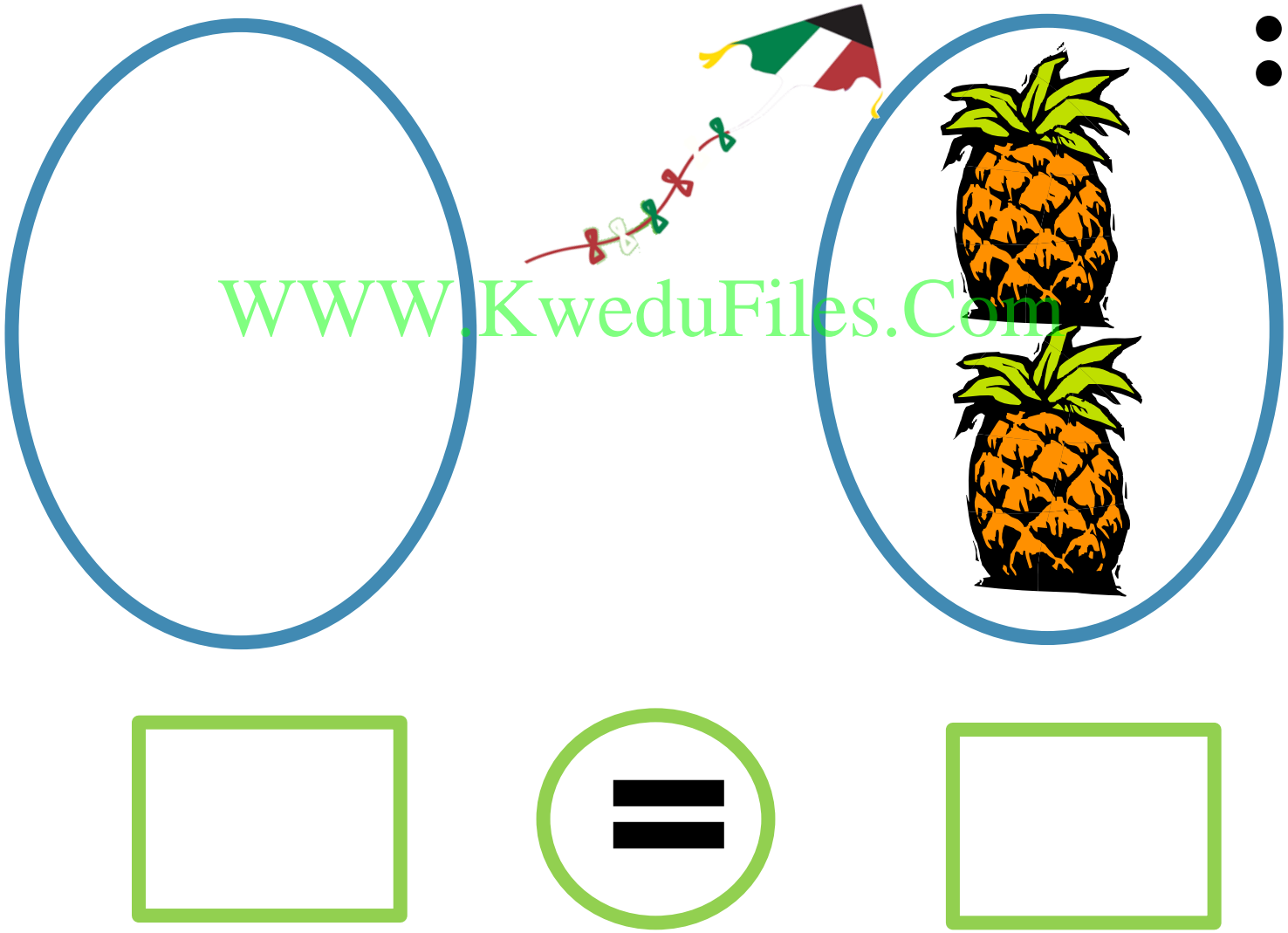

أكمل :

WWW.KweduFiles.Com

العدد ٦

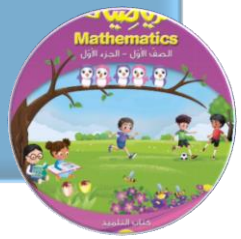

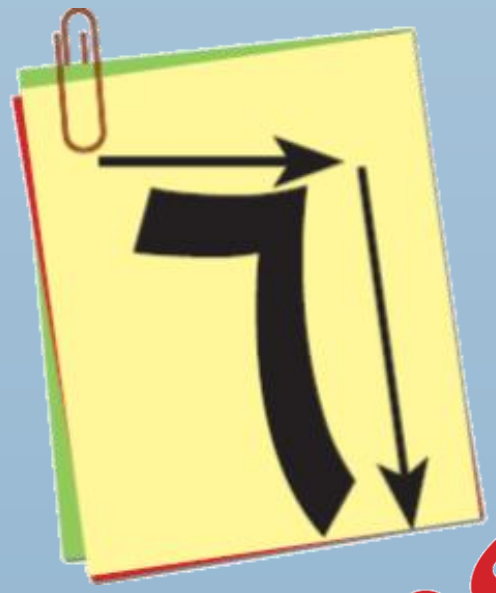

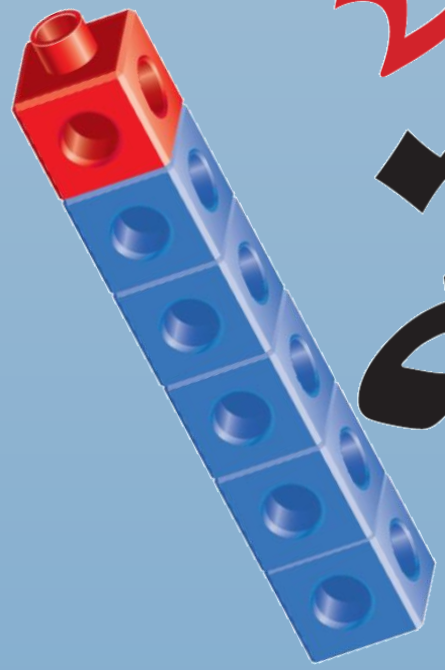

WWW.KweduFiles.Com

بند (٣-٢)

ستة

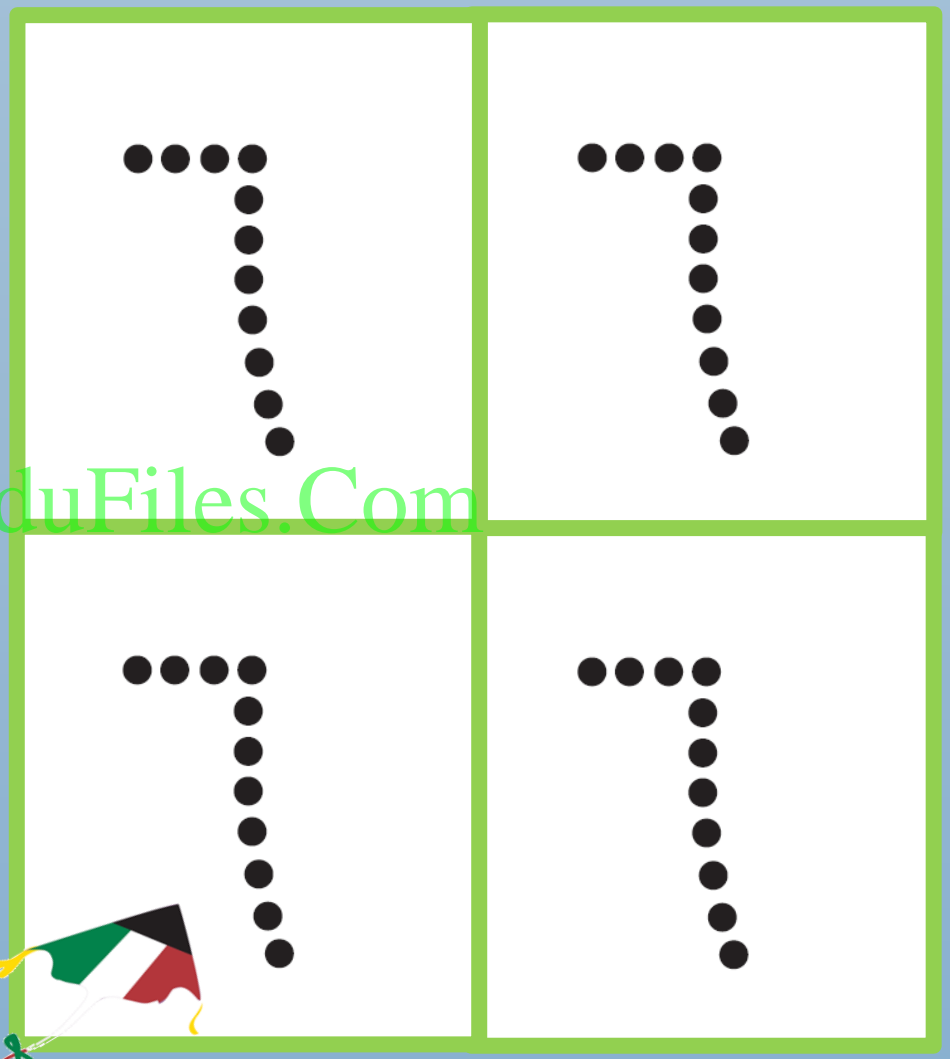

WWW.KweduFiles.Com

لون ٦ لتكون نمطاً مسخدماً لونين فقط

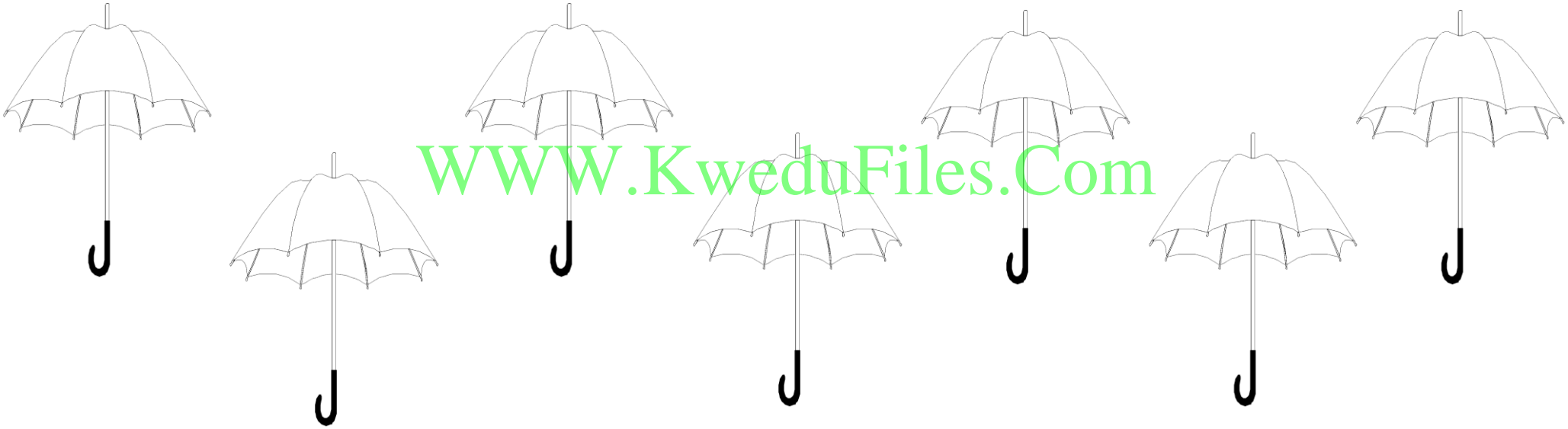

WWW.KweduFiles.Com

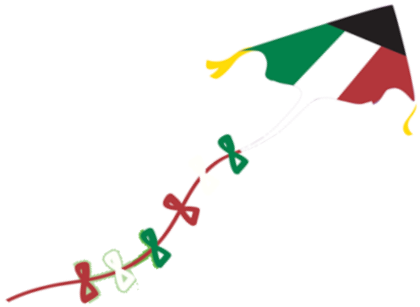

أكمل

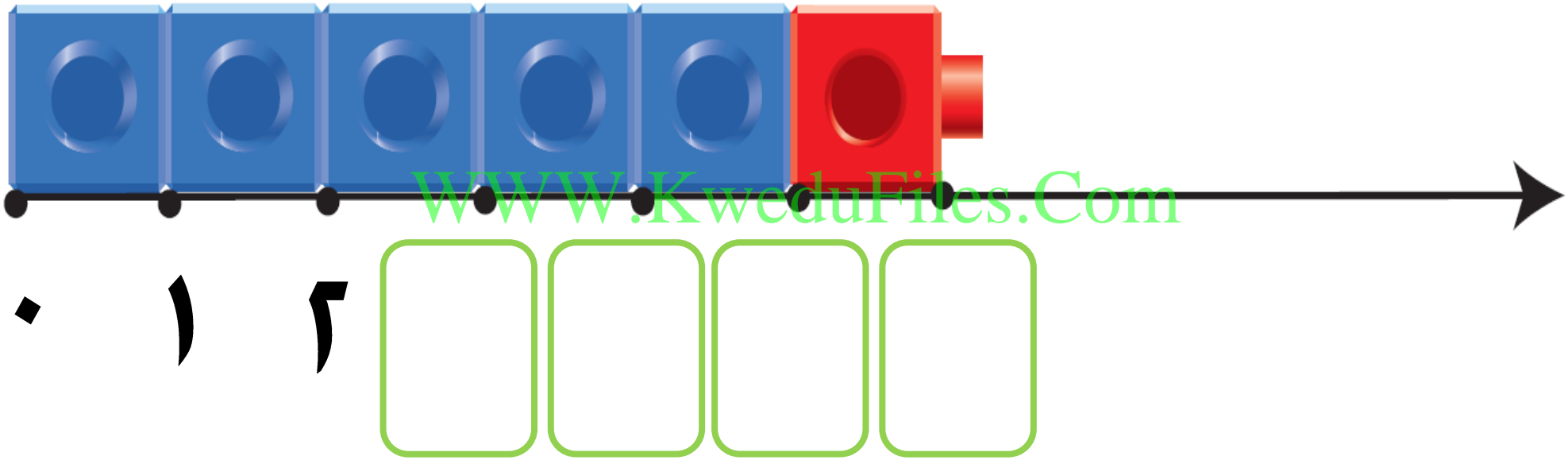

WWW.KweduFiles.Com

استكمل رسم العناصر بحسب العدد الموضح

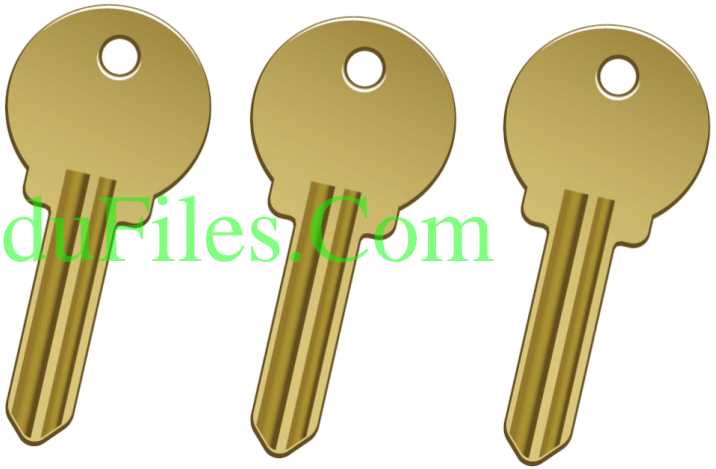

WWW.KweduFiles.Com

٦

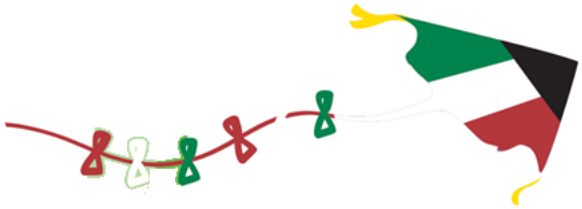

استكمل رسم العناصر بحسب العدد الموضح

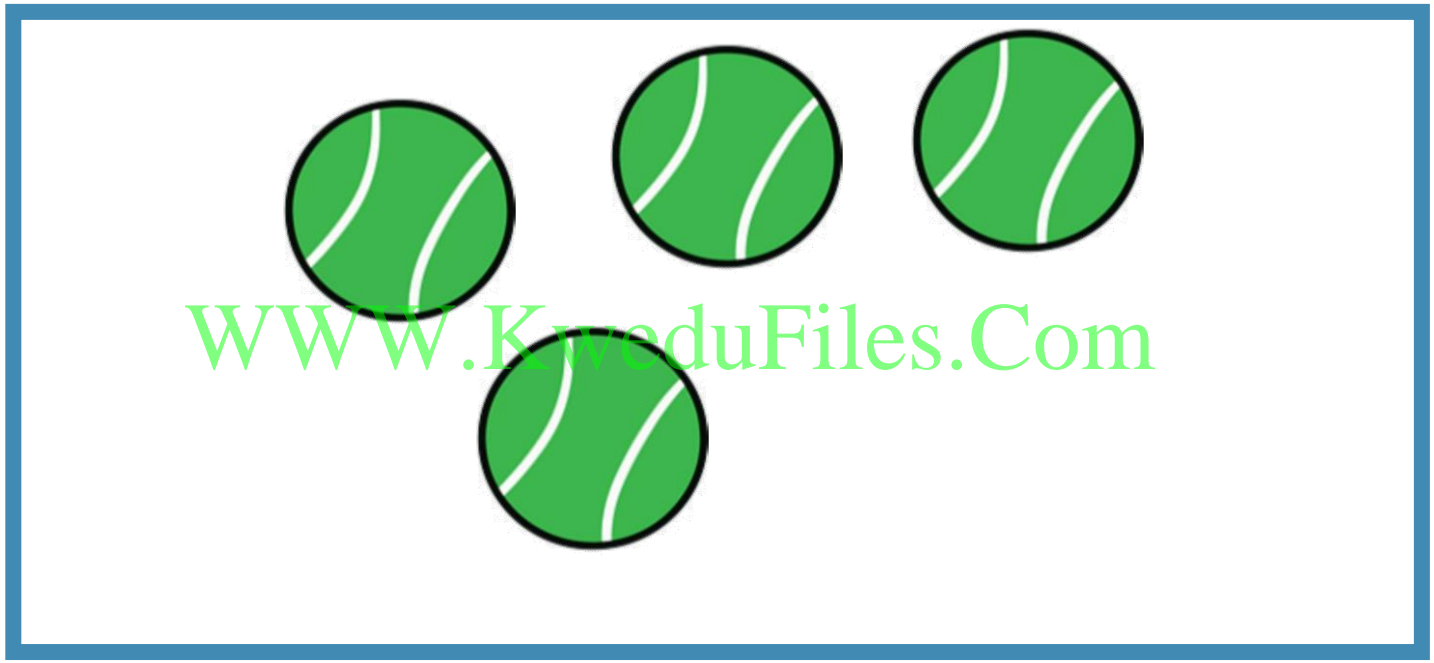

WWW.KweduFiles.Com

٦

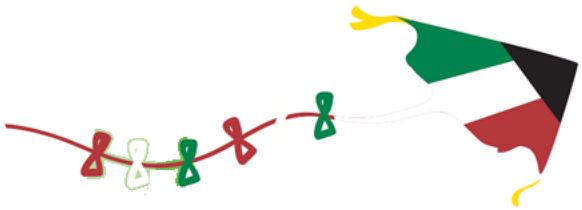

الوحدة ٧

WWW.KuwaitFiles.Com

بند (٣-٣)

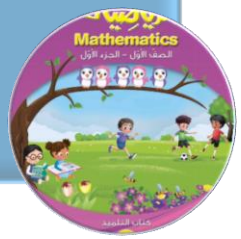

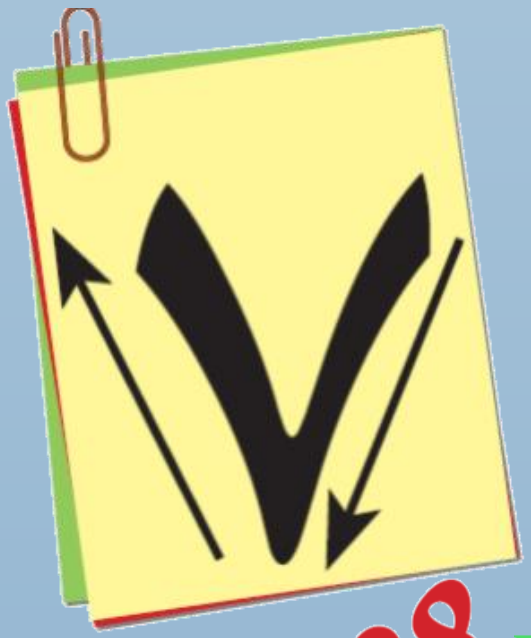

٧

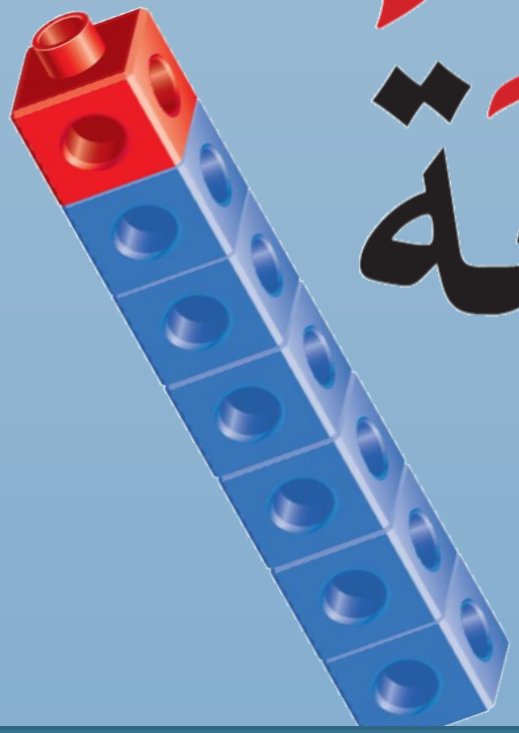

سَبْعَة

WWW.KweduFiles.Com

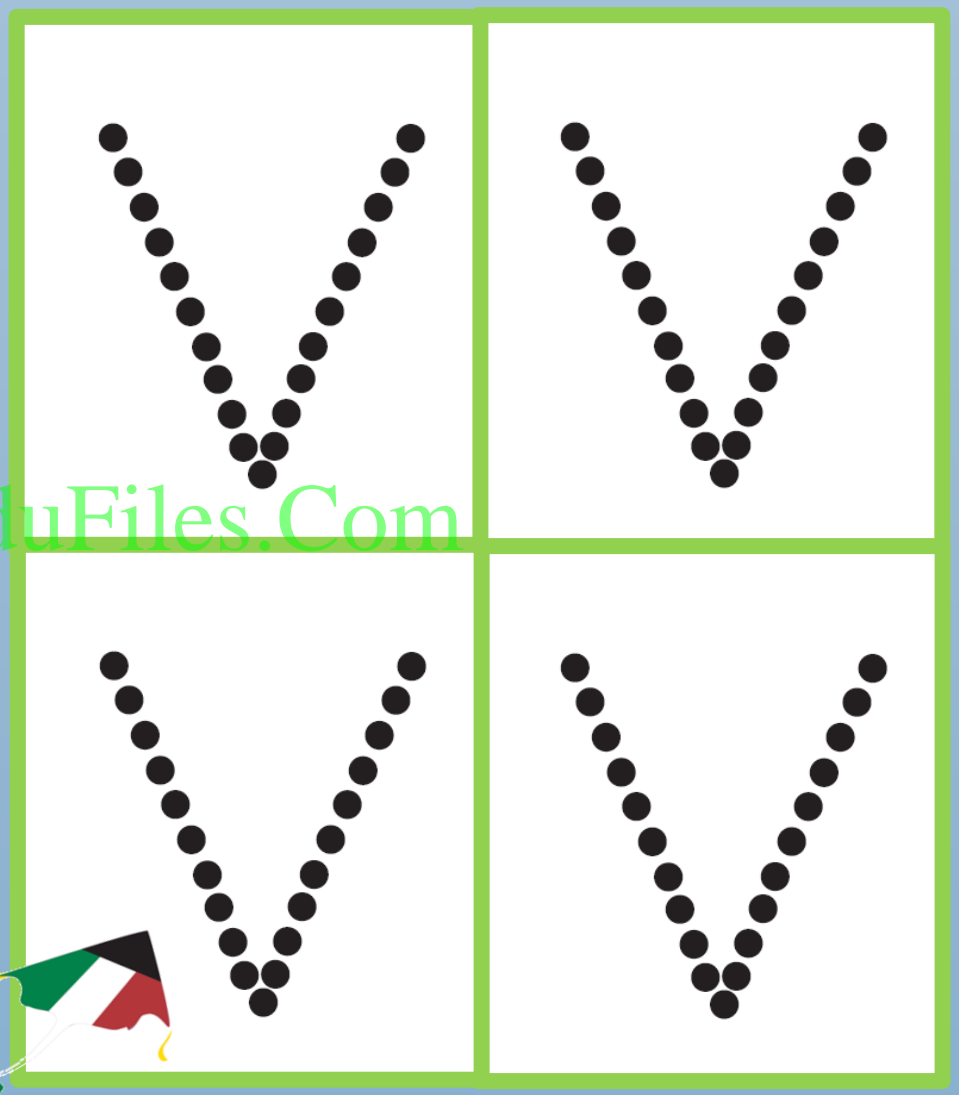

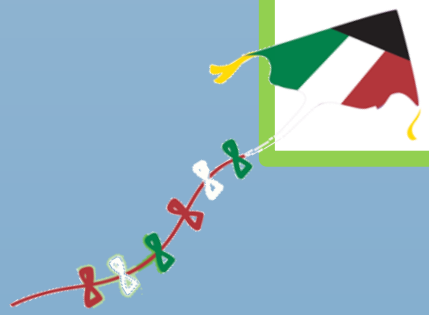

وضعت ليلى ٧ 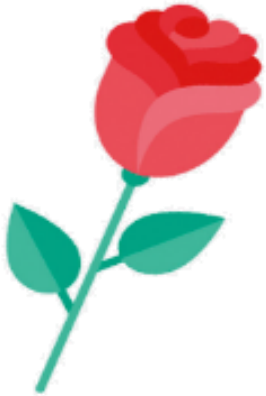 في . 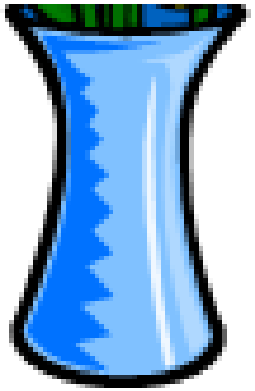

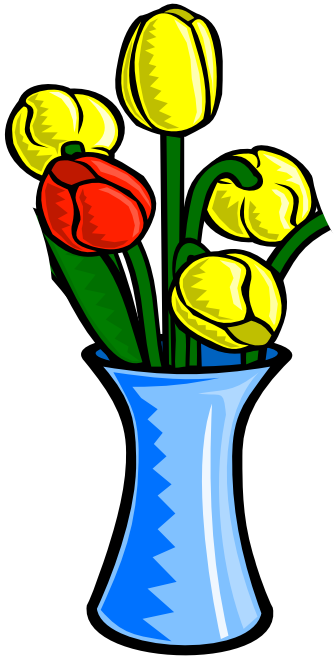

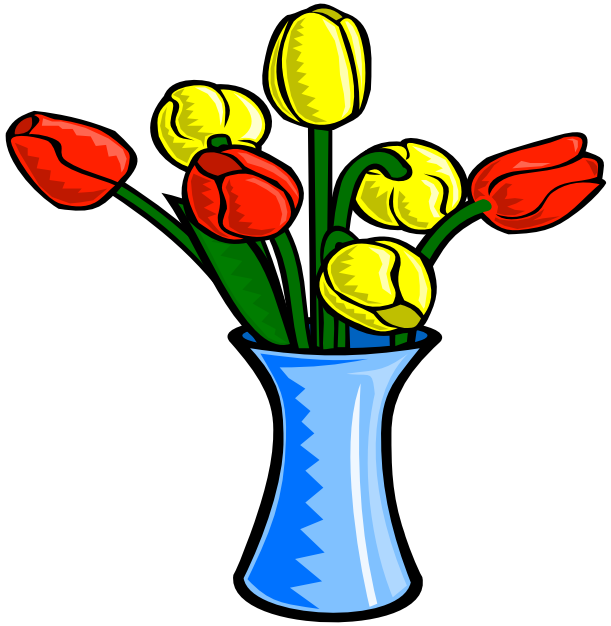

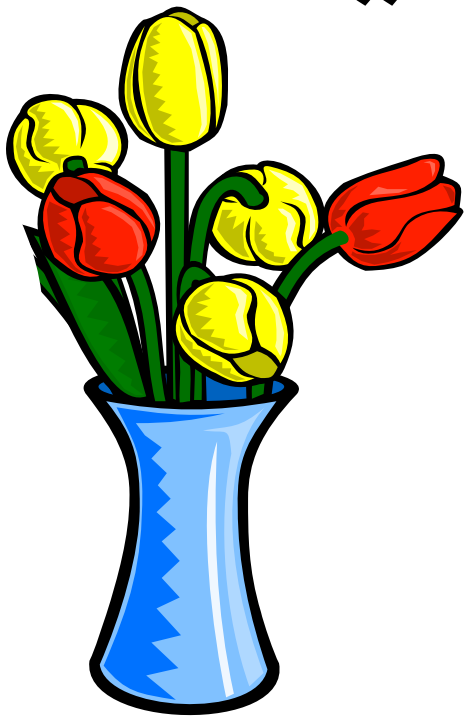

هيا نساعدها في تحويط المزهرية .

WWW.KweduFiles.Com

أكمل

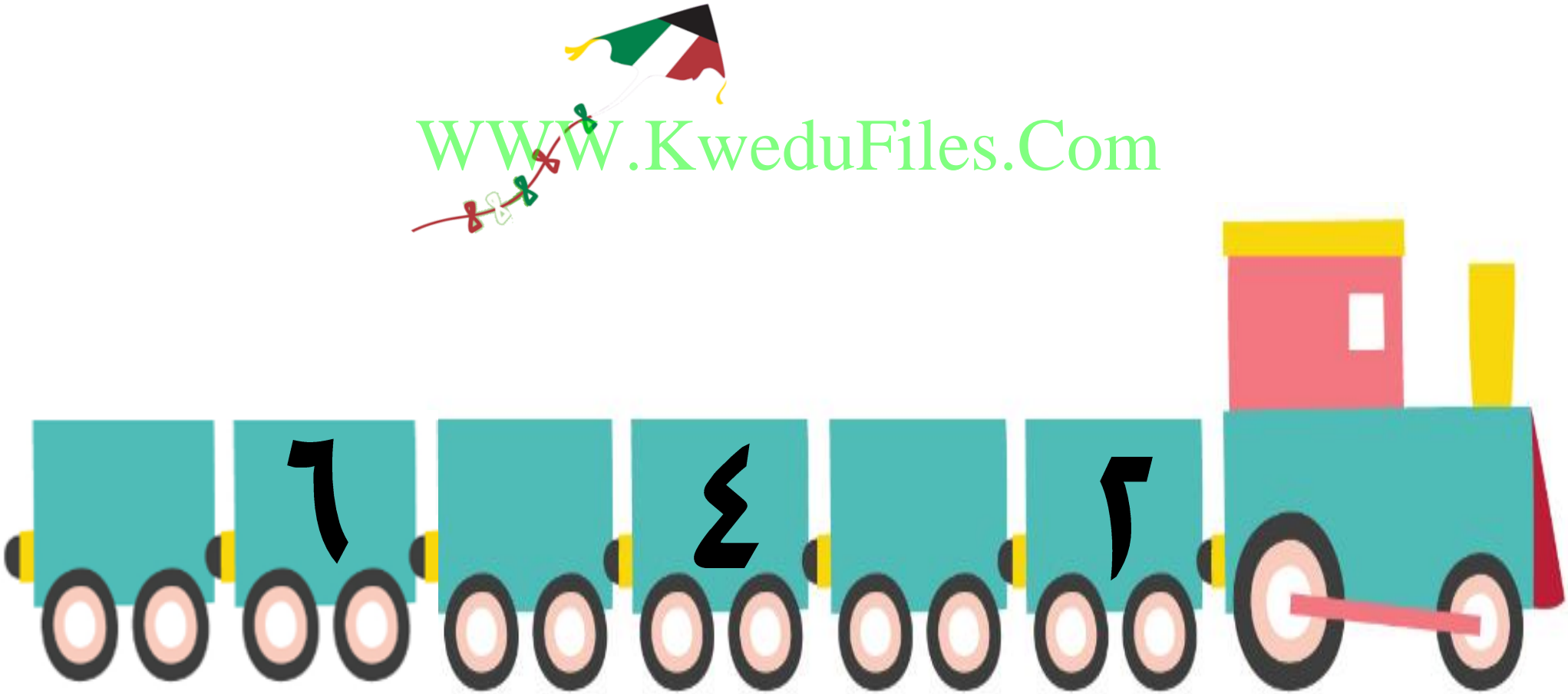

WWW.KweduFiles.Com

لون المكعبات لإيجاد طريقتين لتكوين العدد ٧.استخدم لونين

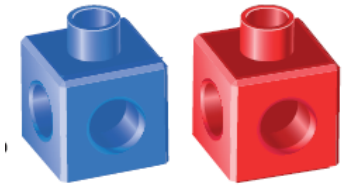

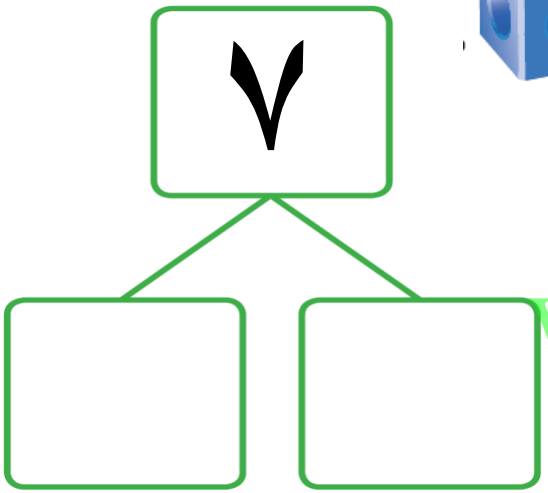

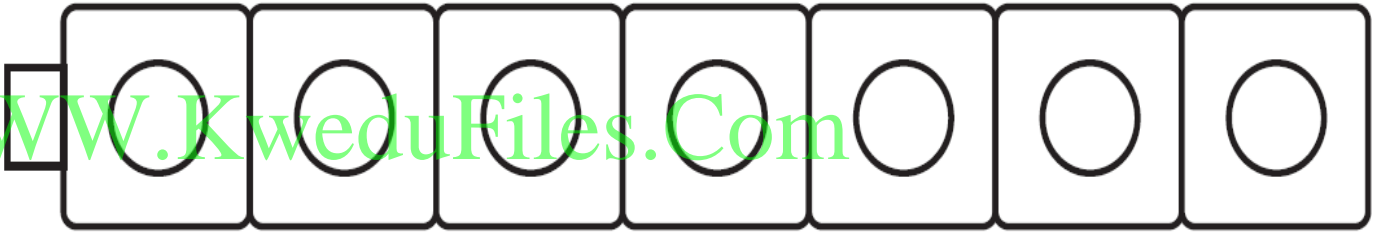

WWW.KweduFiles.Com

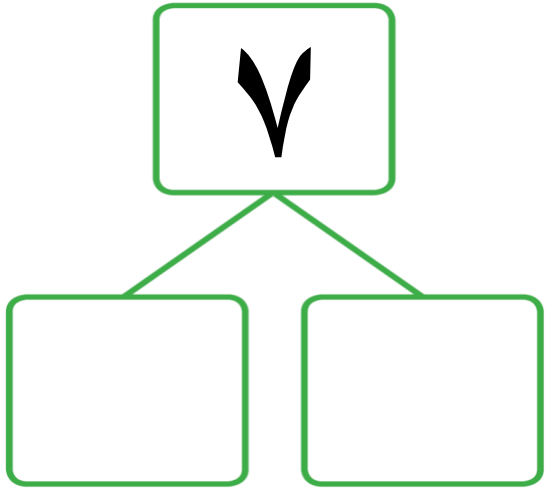

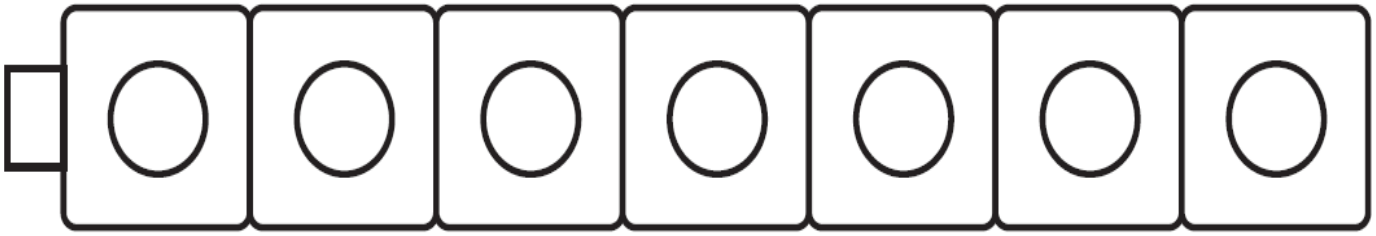

• العدد ٨

WWW.KweduFiles.Com

بند (٣-٤)

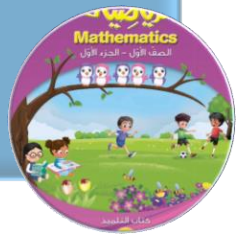

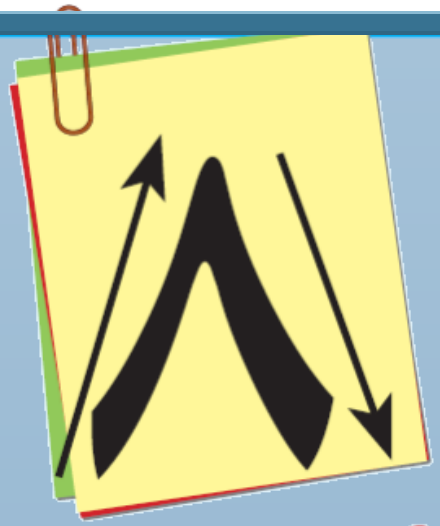

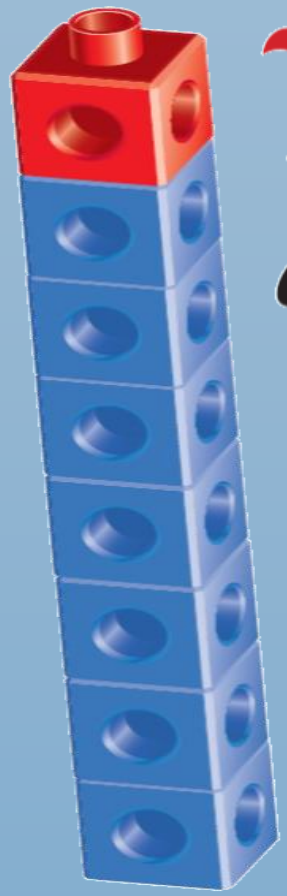

ثَمانِيَةٌ

WWW.KweduFiles.Com

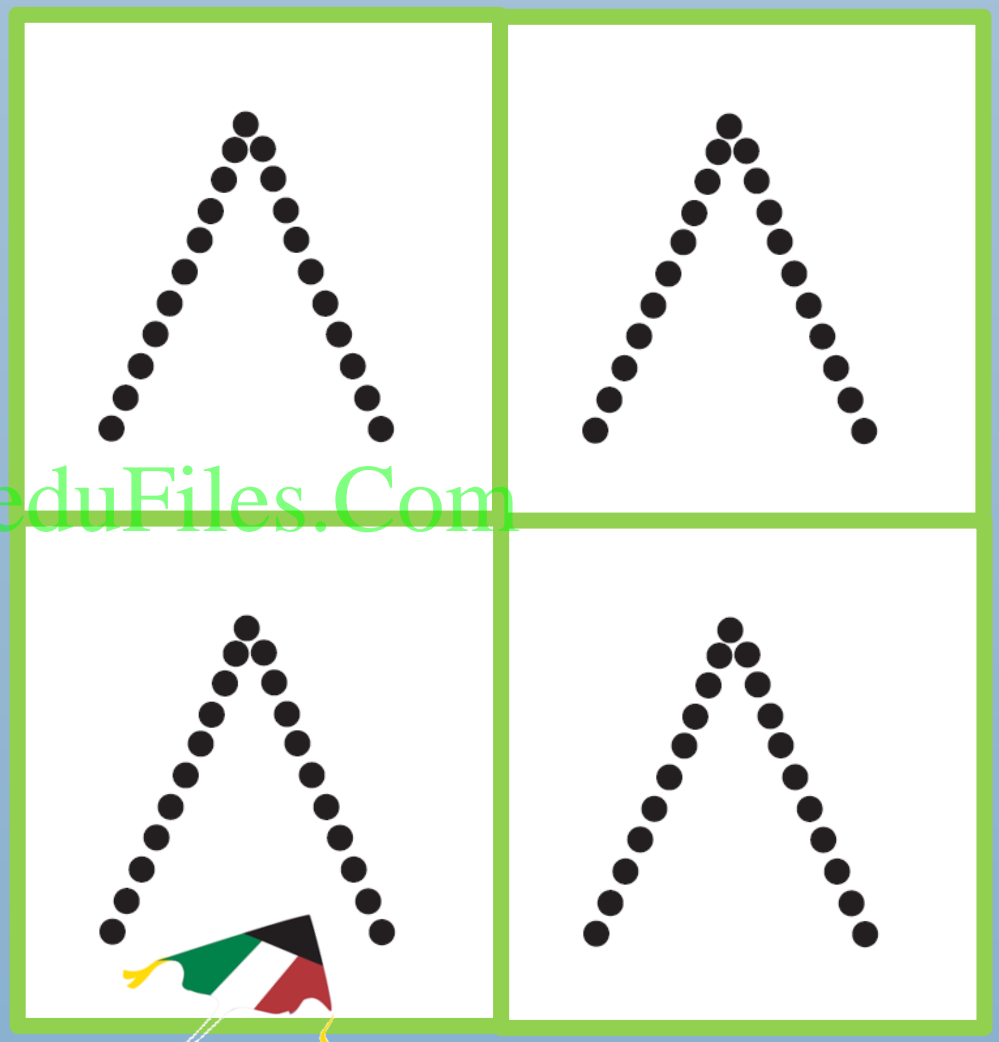

أكمل

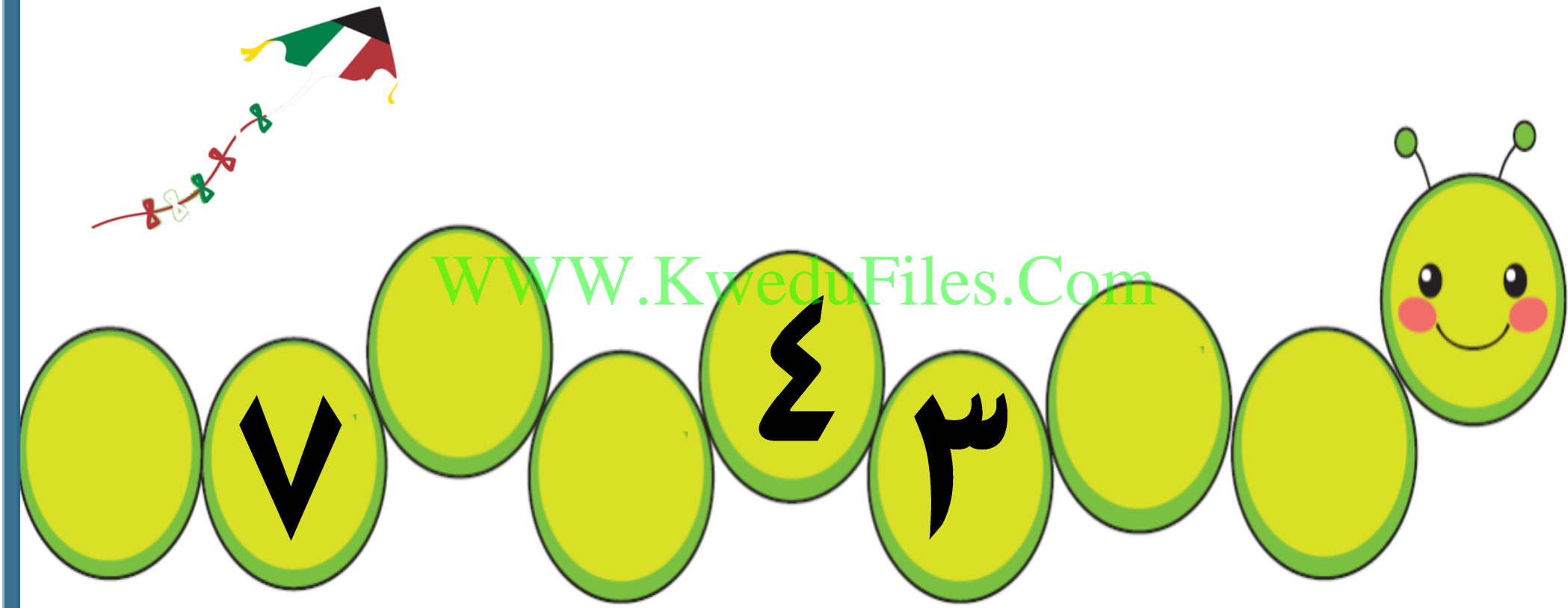

WWW.KweduFiles.Com

استخدم ● ● لإيجاد طرق مختلفة لتكوين العدد ٨ :

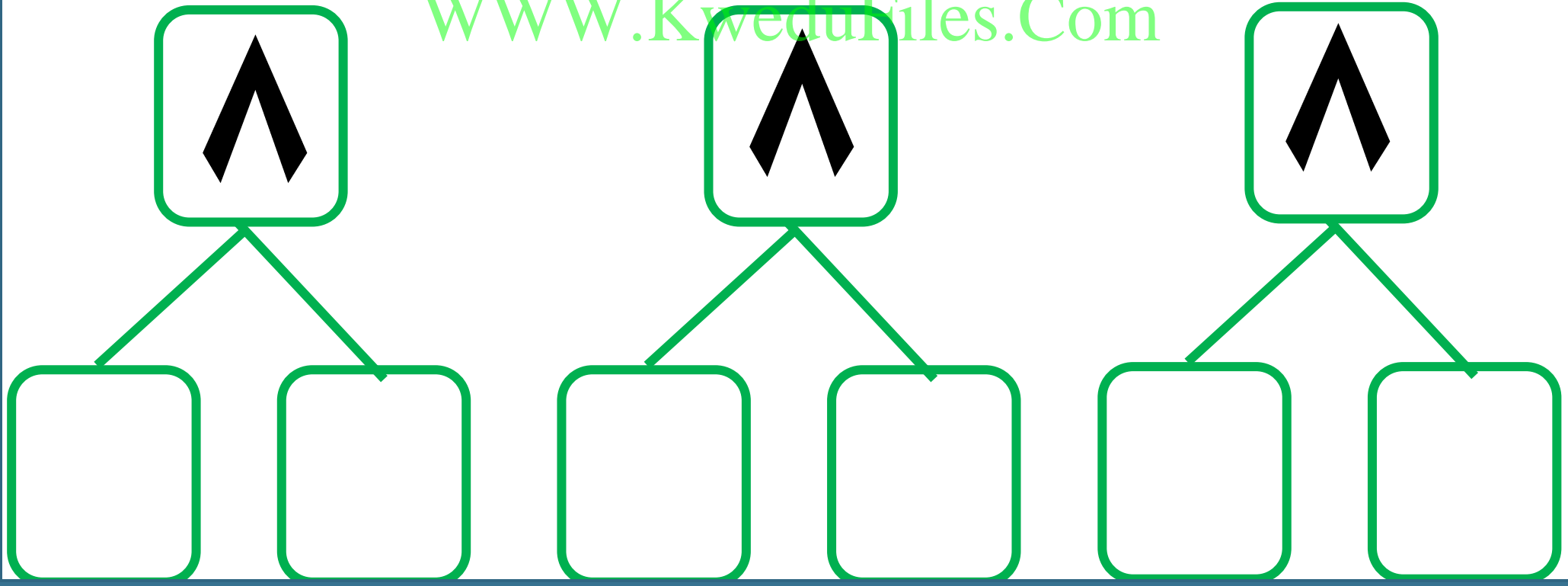

WWW.KweduFiles.Com

قارن . اكتب رمز العلاقة المناسب < أو > أو =

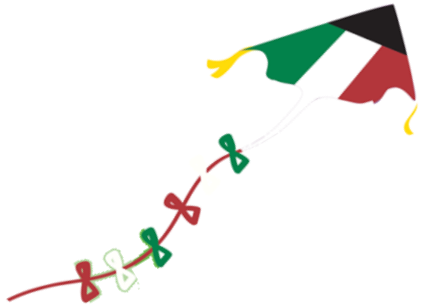

٨ ◯ ٦

٨ ◯ ٨

٢ ◯ ٨

WWW.KweduFiles.Com

العدد ٩

WWW.KwedaFiles.Com

بند (٣-٥)

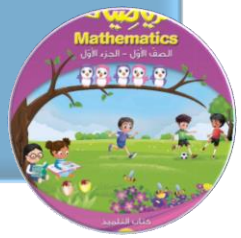

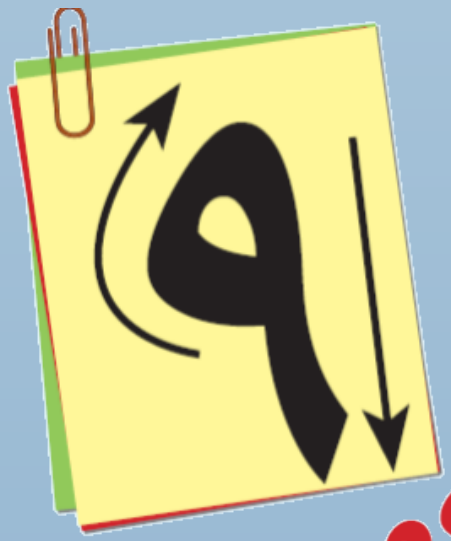

تِسعة

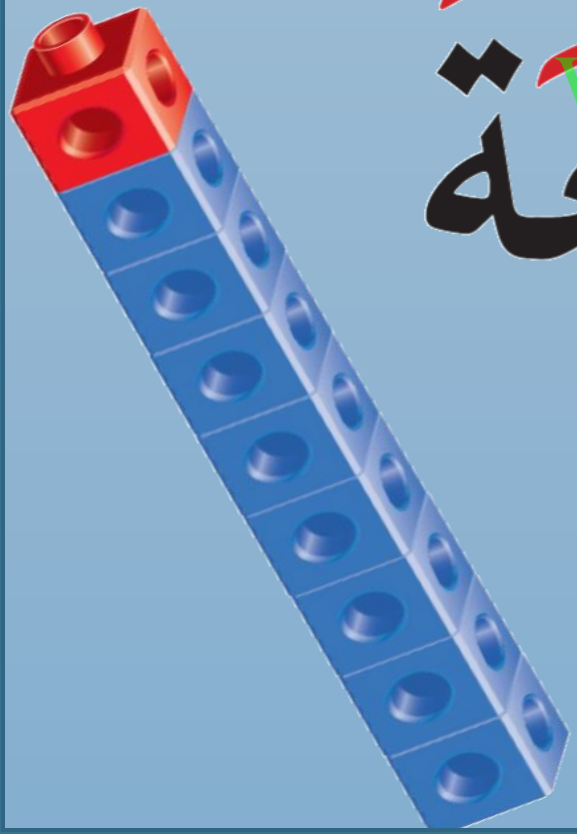

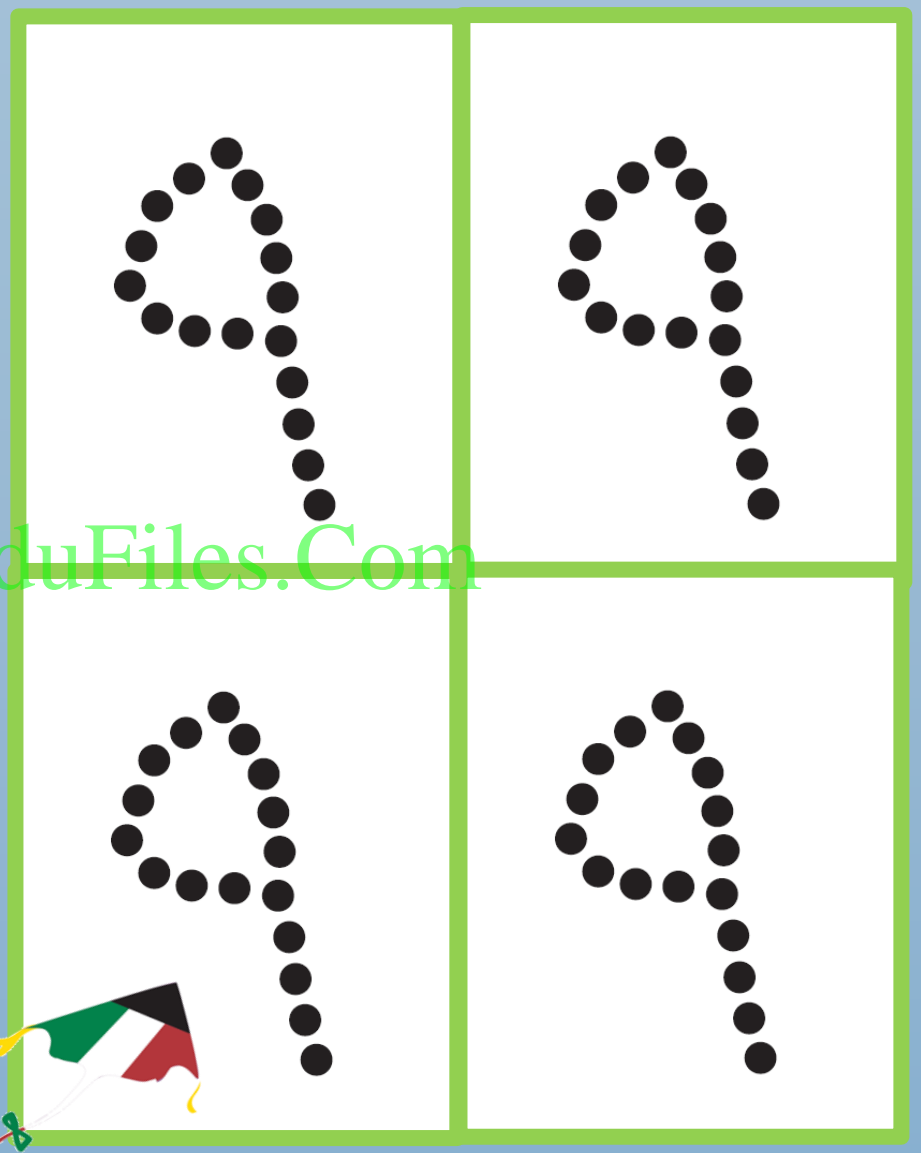

WWW.KweduFiles.Com

أكمل □

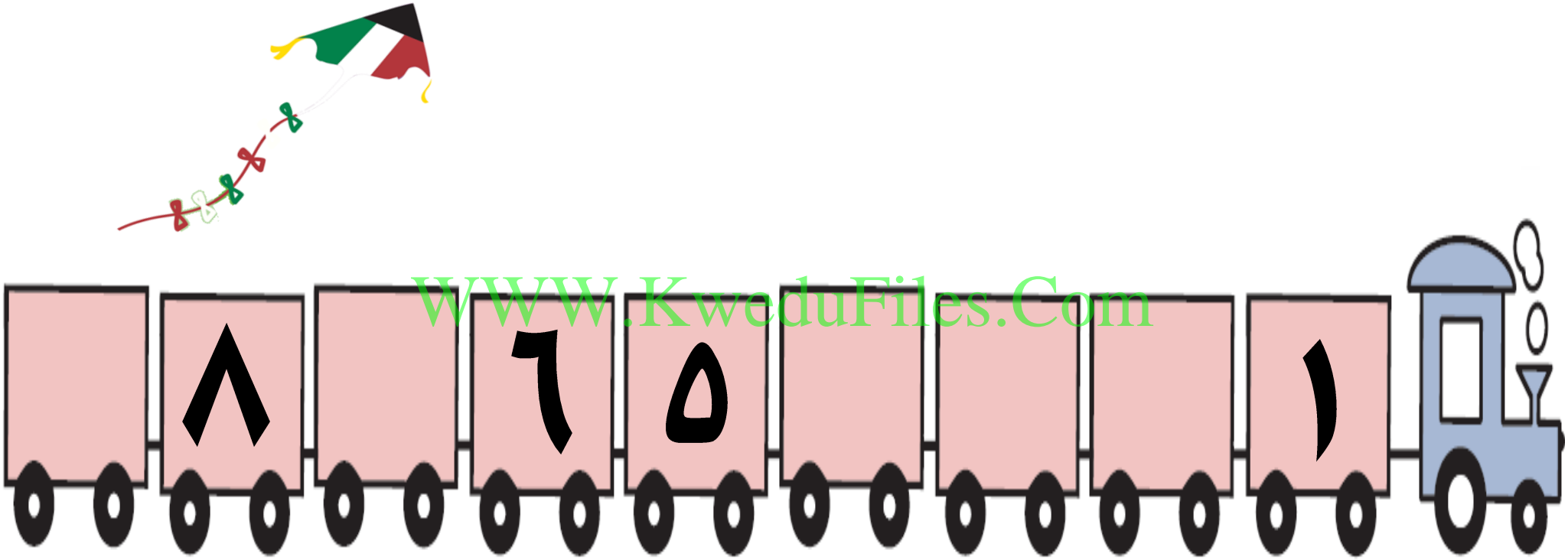

WWW.KweduFiles.Com

استكمل رسم العناصر بحسب العدد الموضح رمزه

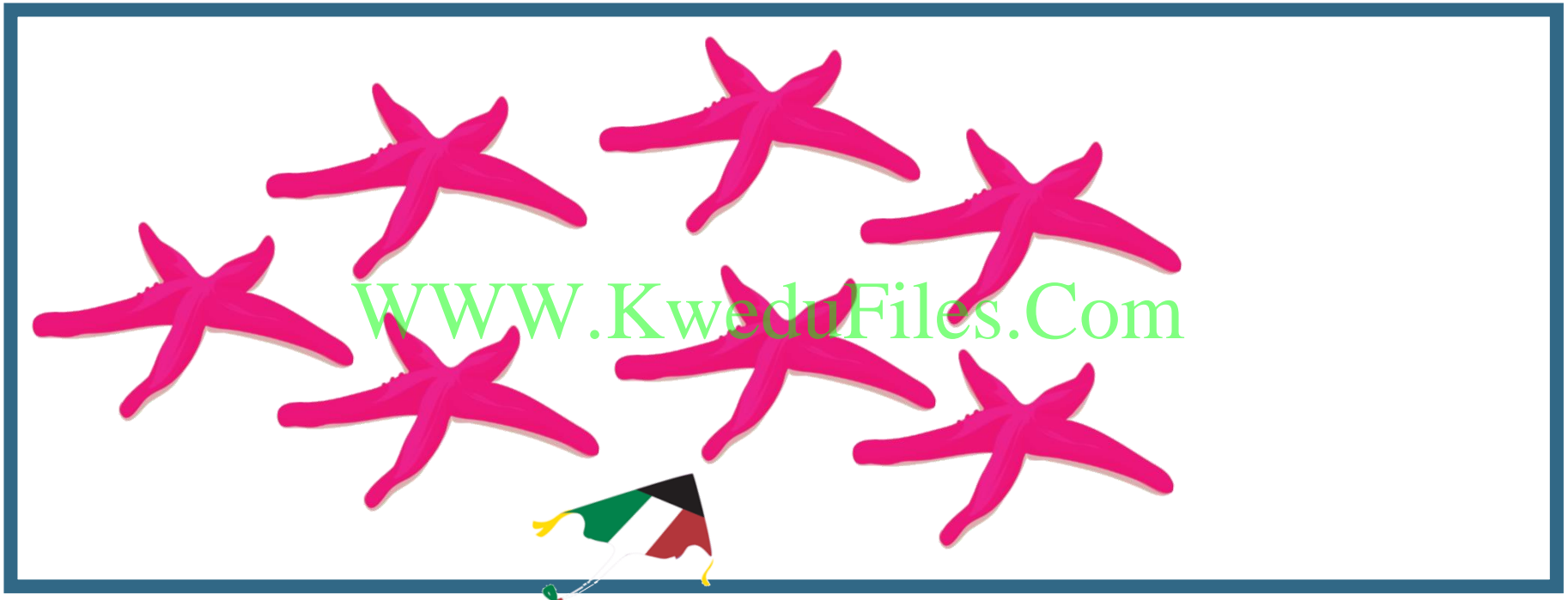

WWW.KweduFiles.Com

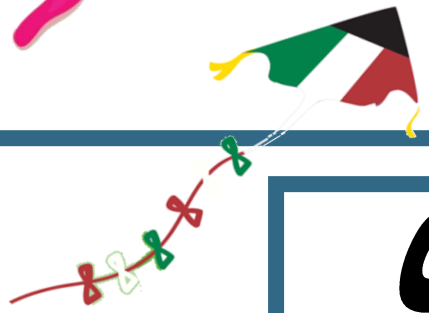

٩

استكمل رسم العناصر بحسب العدد الموضح رمزه

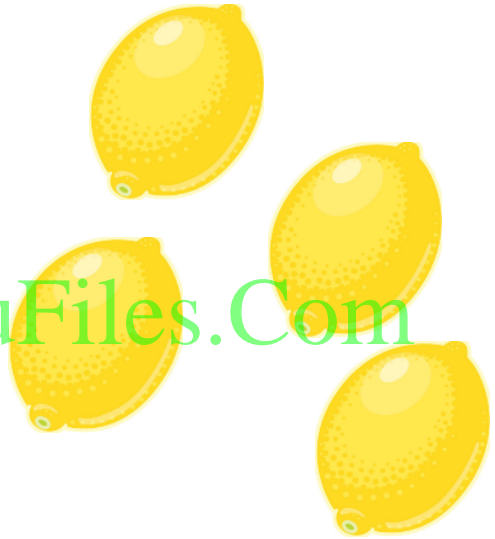

WWW.KweduFiles.Com

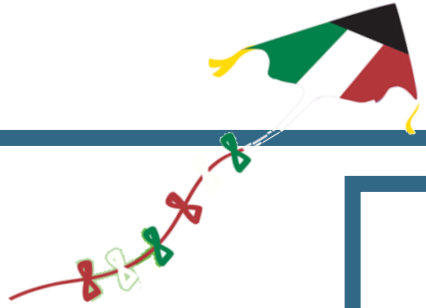

٩

أيهما أكبر: ٩ أم ٦؟ وضح إجابتك بالرسم

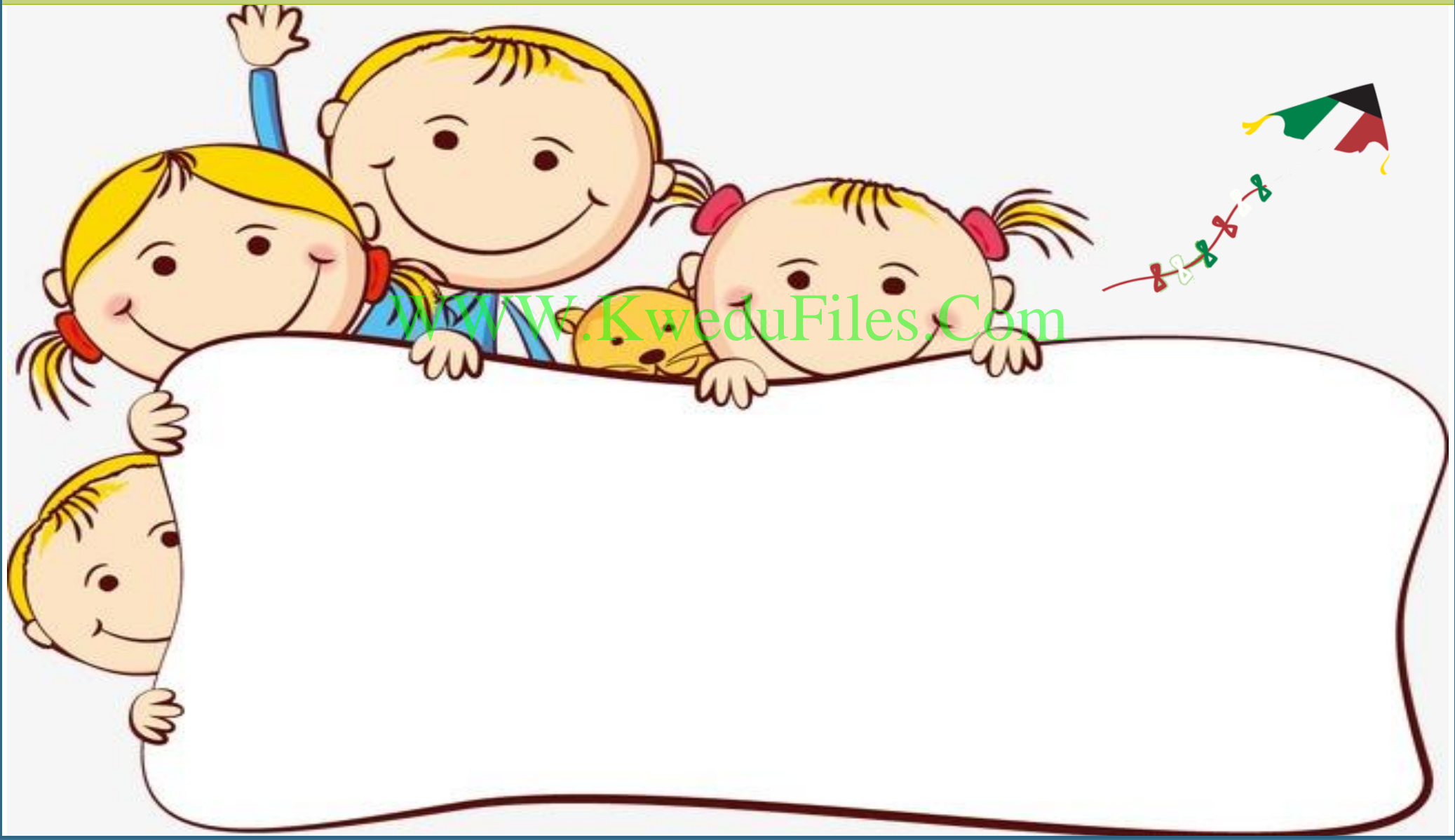

WWW.KweduFiles.Com

العدد صفر

WWW.KweduFiles.Com

بند (٣-٦)

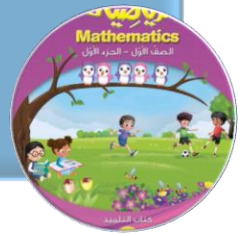

أكمل. حدد موقع العدد صفر على خط الأعداد

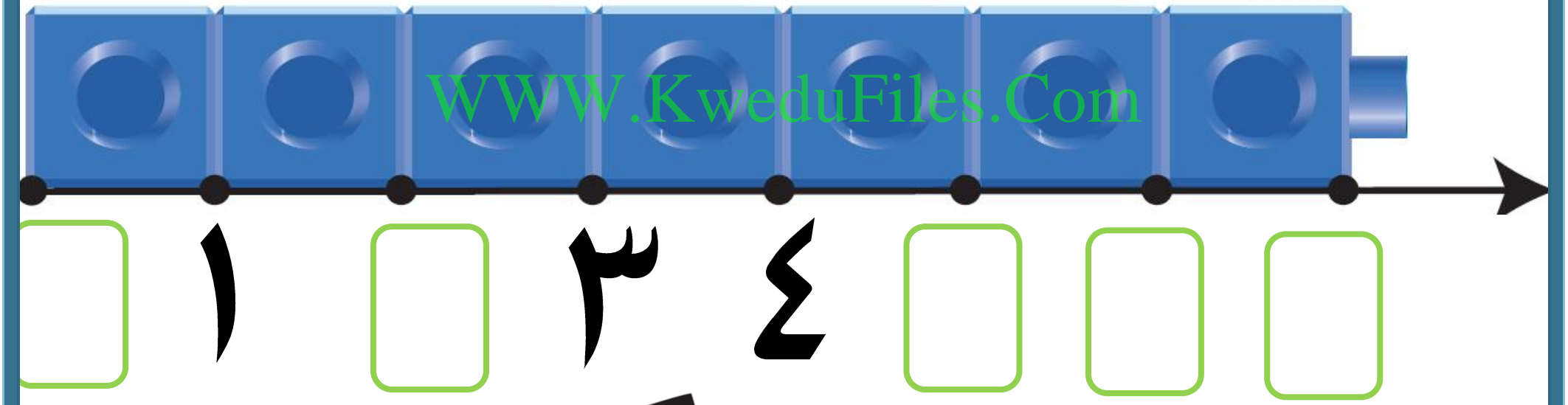

WWW.KweduFiles.Com

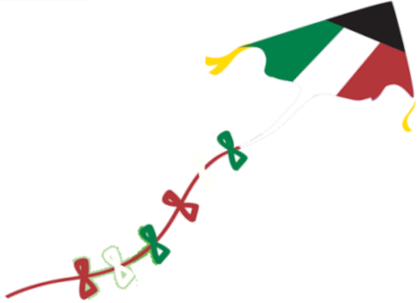

اكتب عدد 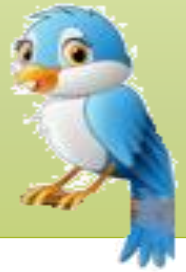 احك قصة رياضية عما تشاهده

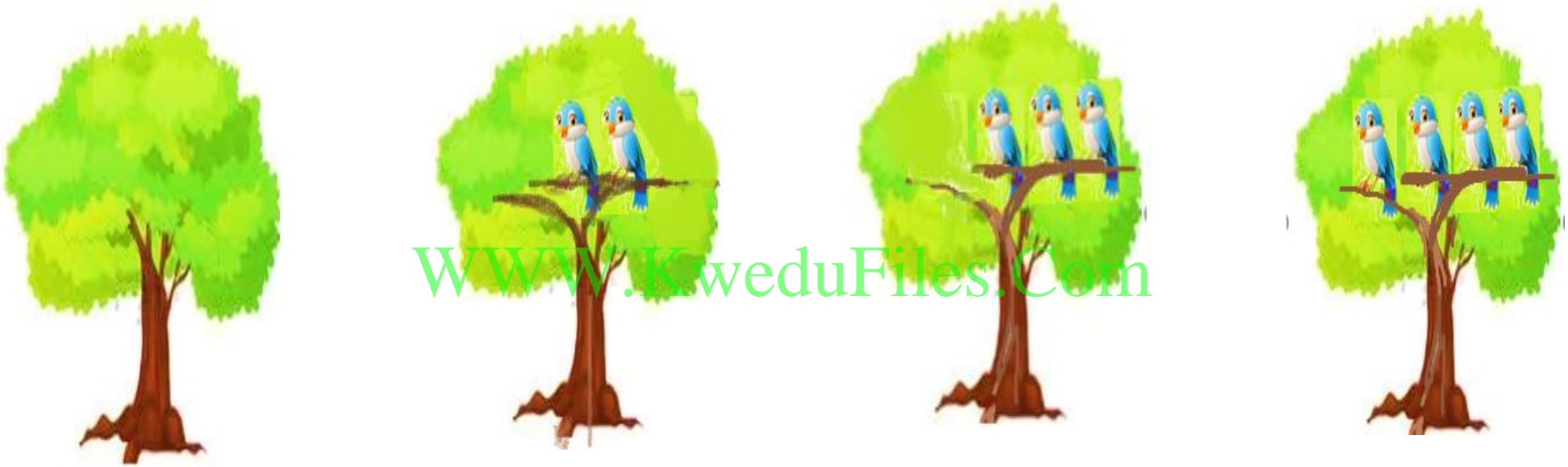

WWW.KweduFiles.Com

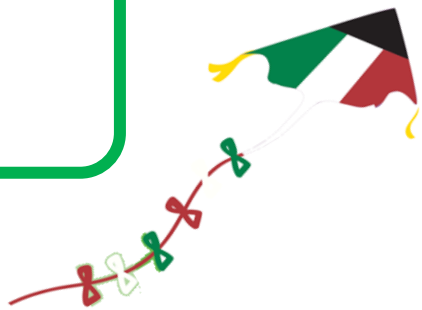

قارن . اكتب رمز العلاقة المناسب < أو > أو =

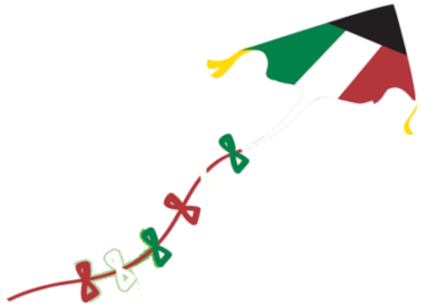

١ ○ ٠

٠ ○ ٧

٦ ○ ٠

WWW.KweduFiles.Com

العدد ١٠

WWW.Kweduf iles.Com

بند (٣-٧)

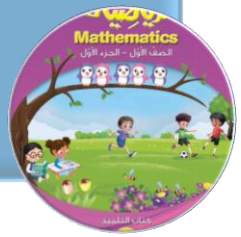

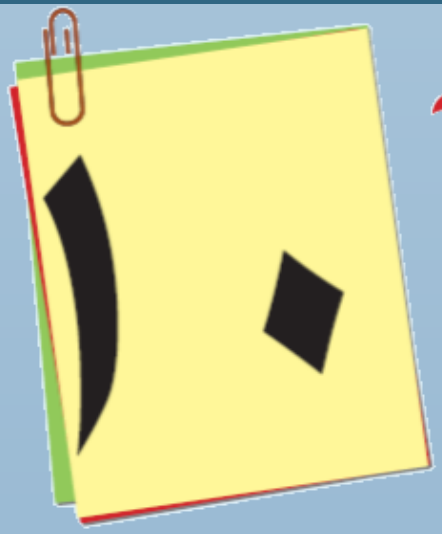

عَشَرَةٌ

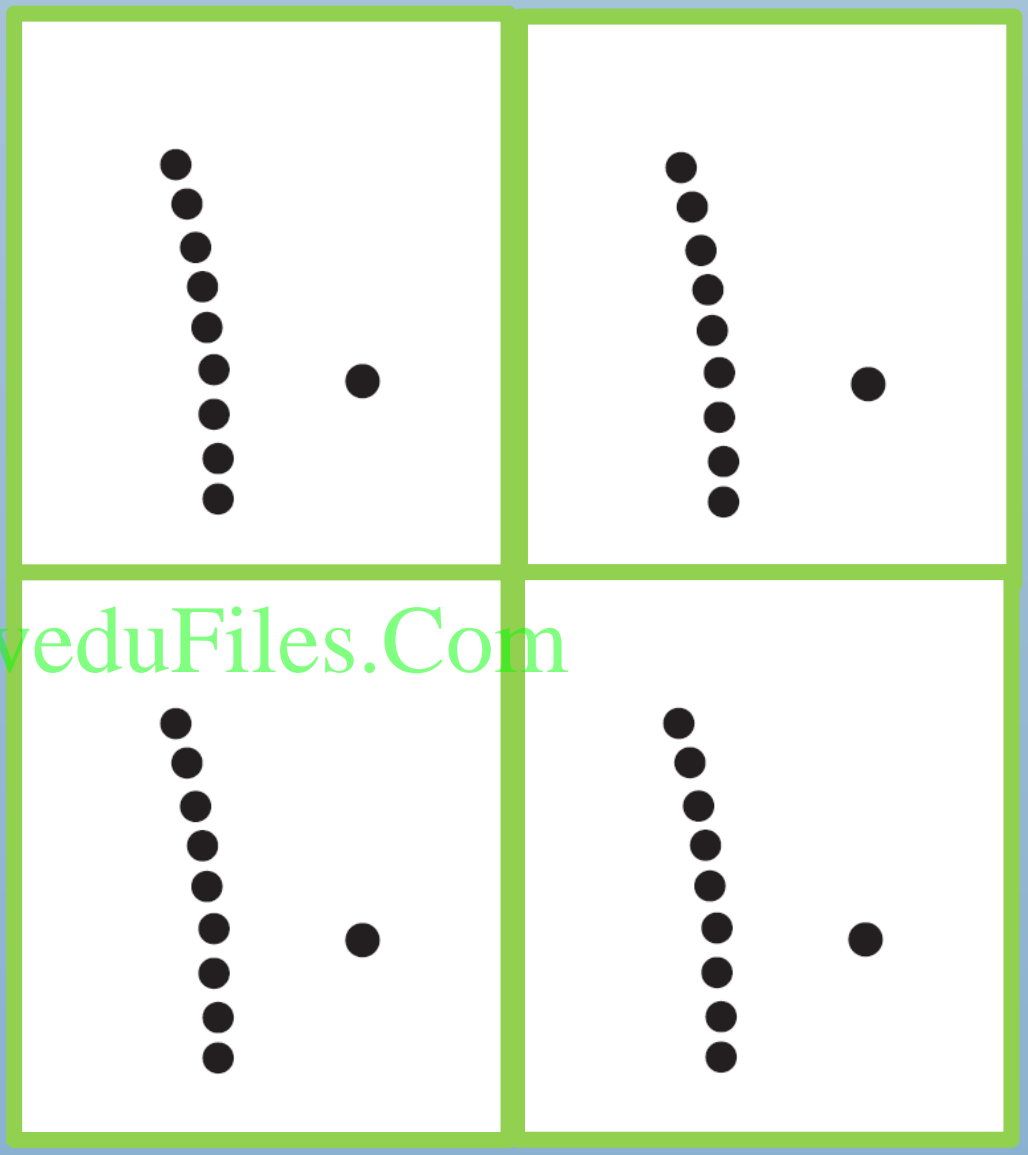

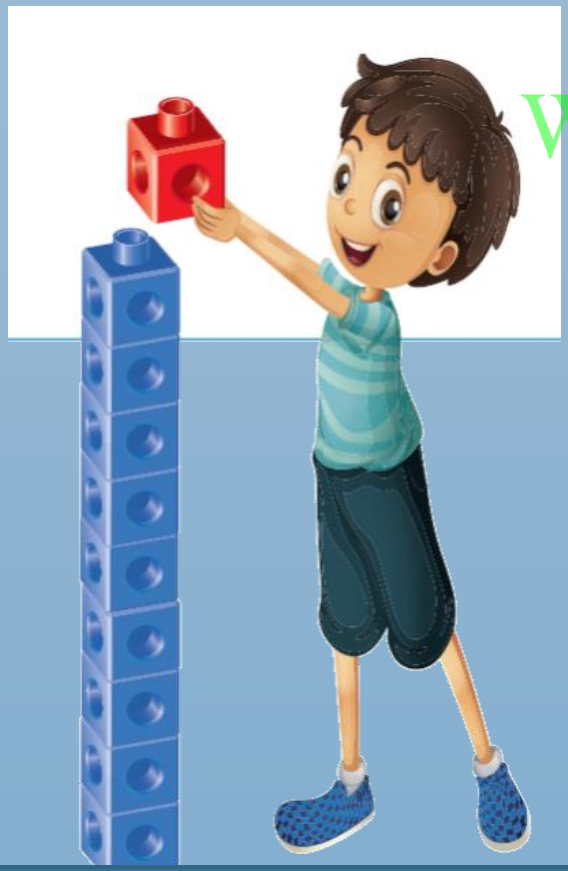

WWW.KweduFiles.Com

أكمل. حدد موقع العدد ١٠ على خط الأعداد

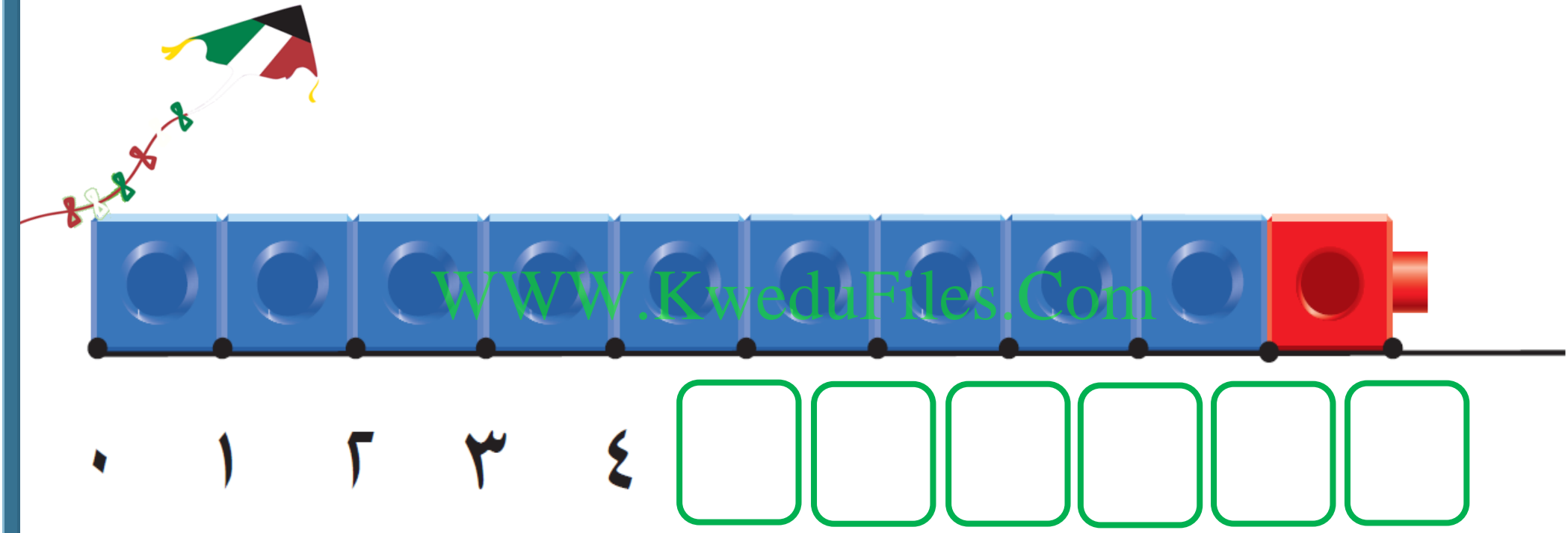

WWW.KweduFiles.Com

اكتب رمز العدد الممثل

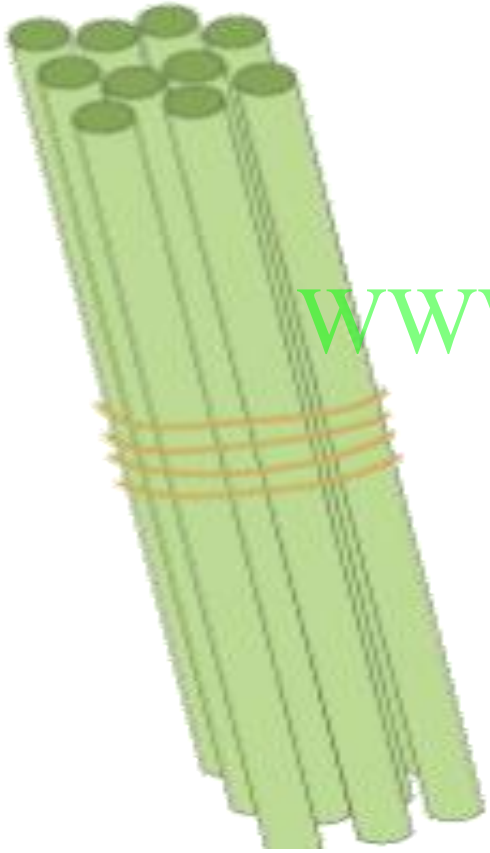

WWW.KweduFiles.Com

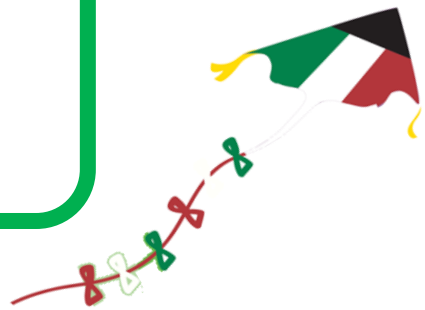

اكتب رمز العدد الممثل

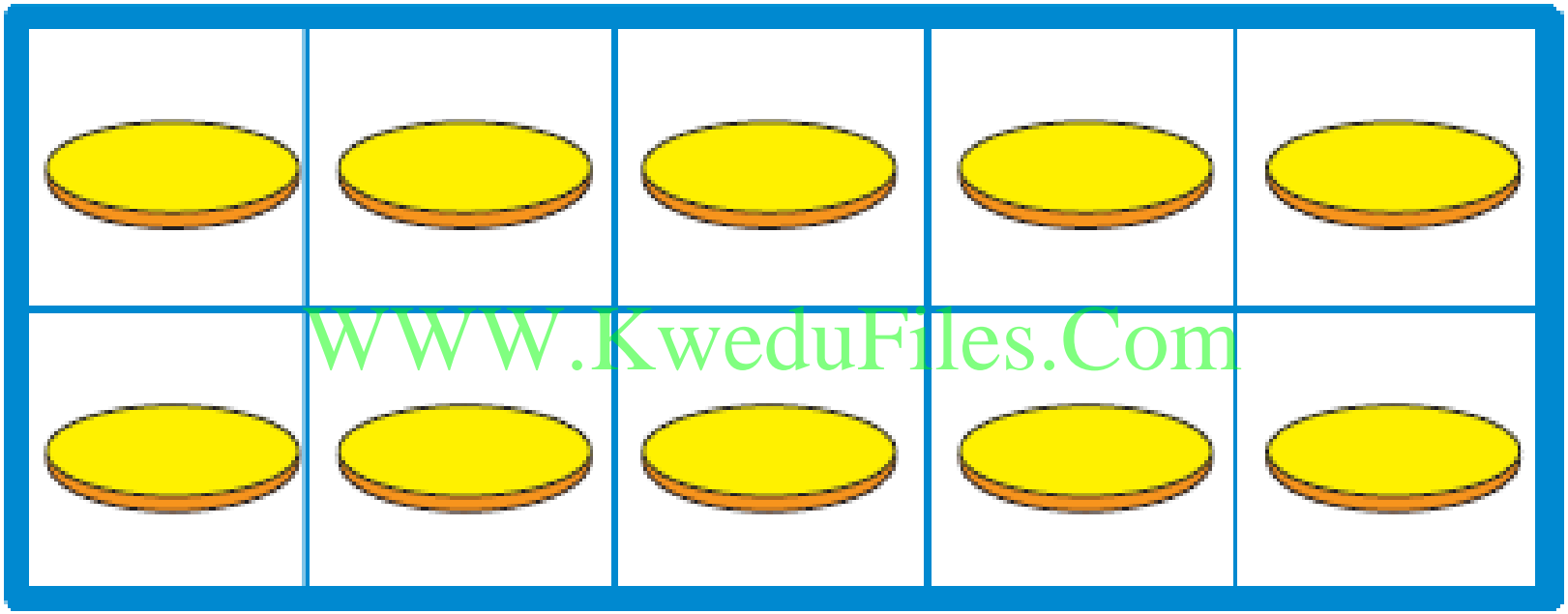

WWW.KweduFiles.Com

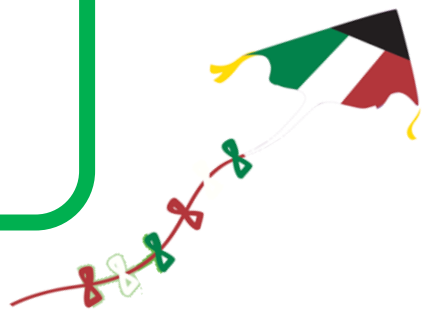

اكتب رمز العدد الممثل

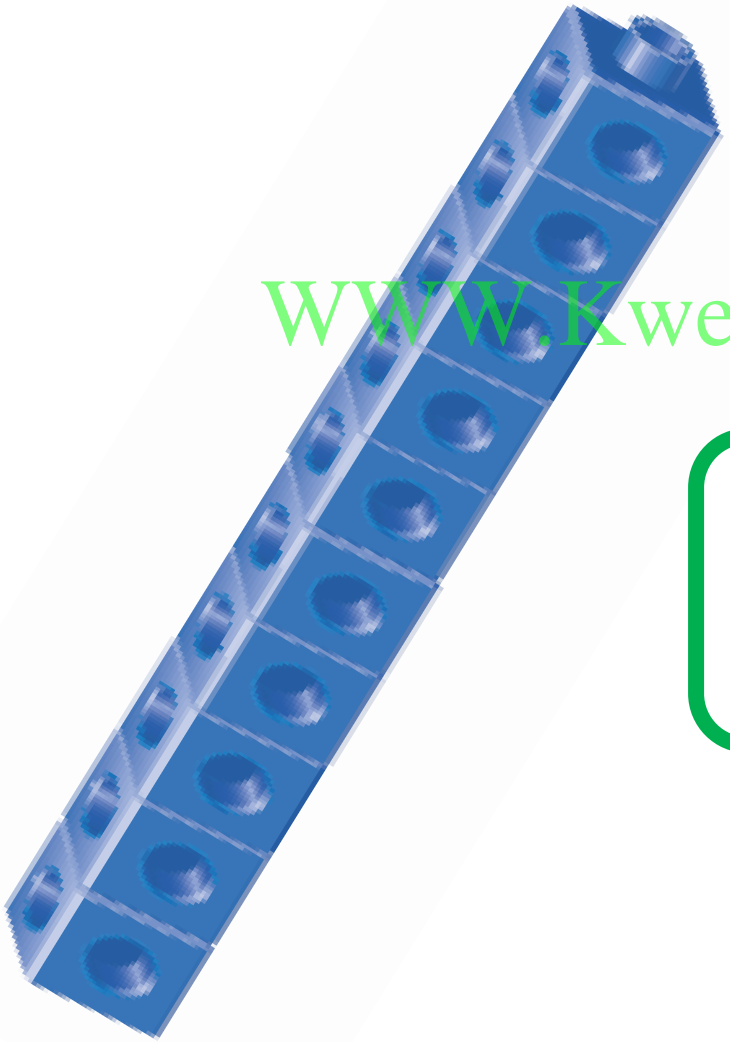

WWW.KweduFiles.Com

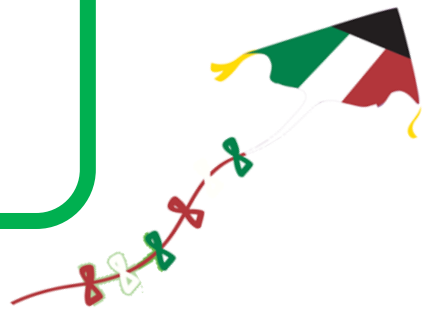

استخدم لإيجاد طرق مختلفة لتكوين العدد ١٠

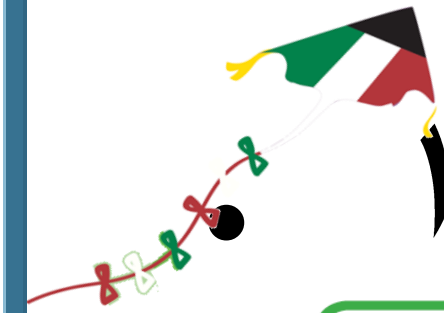

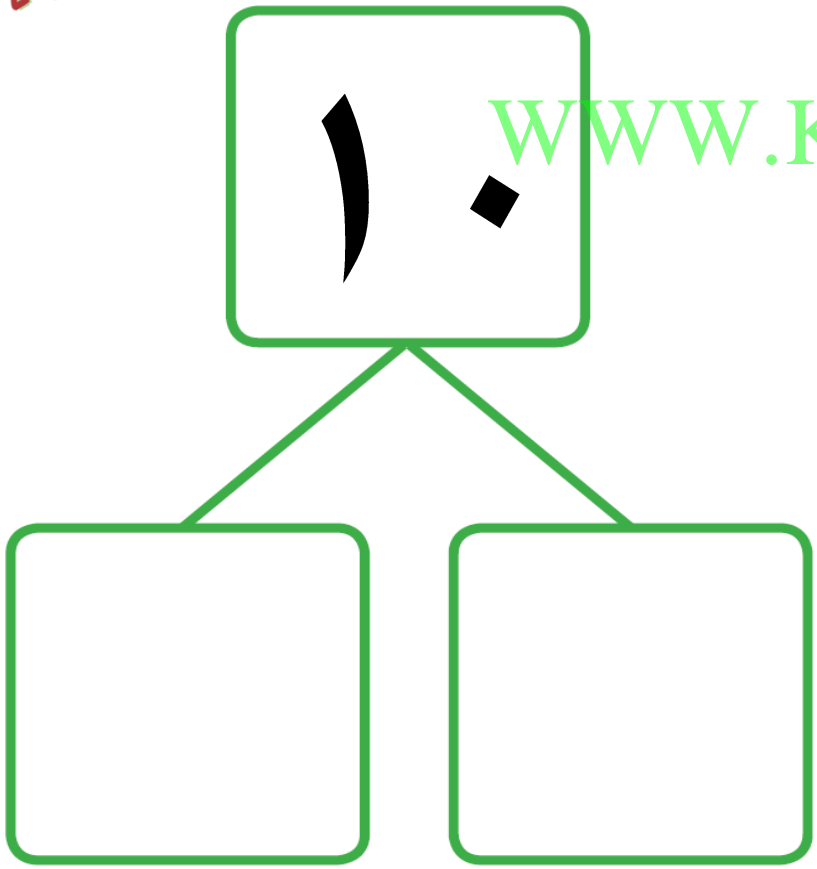

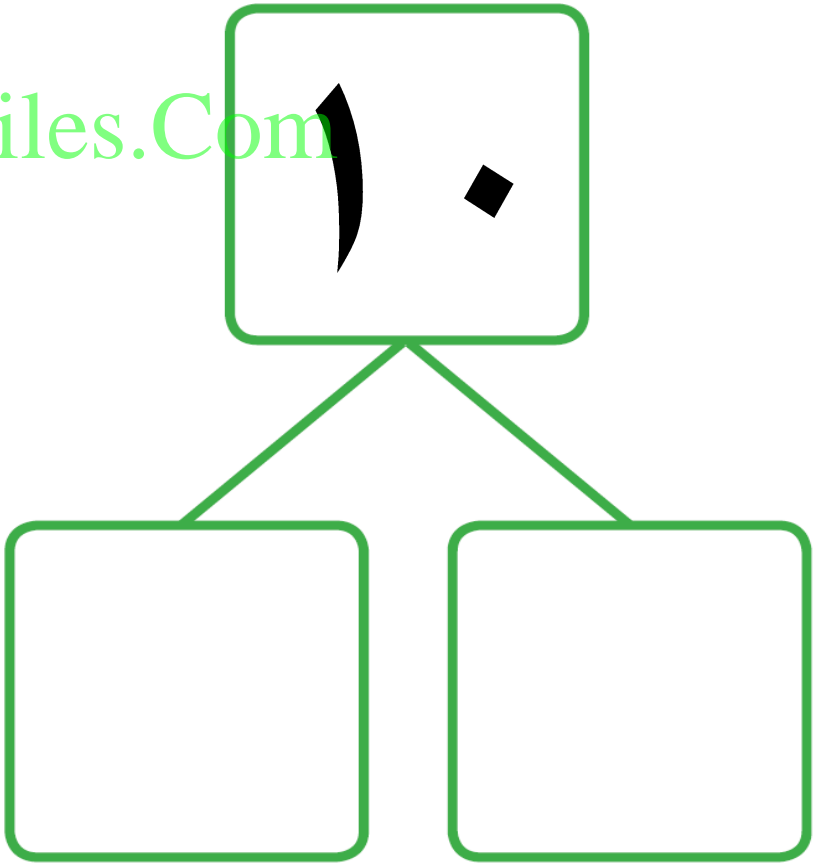

WWW.KweduFiles.Com

العدد ١١

WWW.KweduFiles.Com

بند (٣-٨)

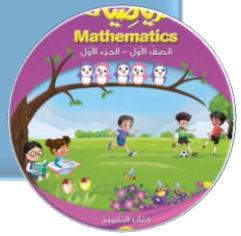

١١

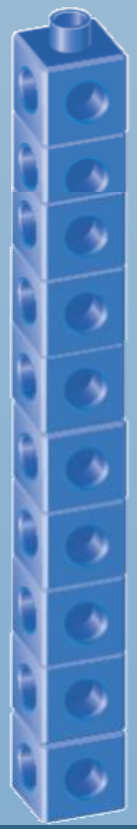

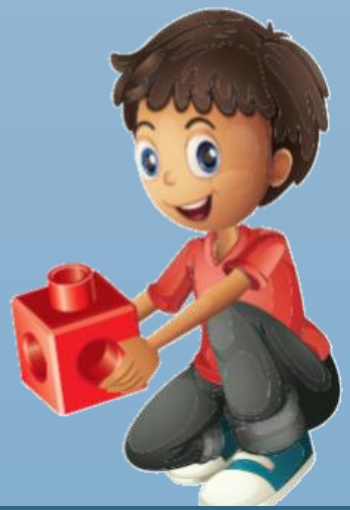

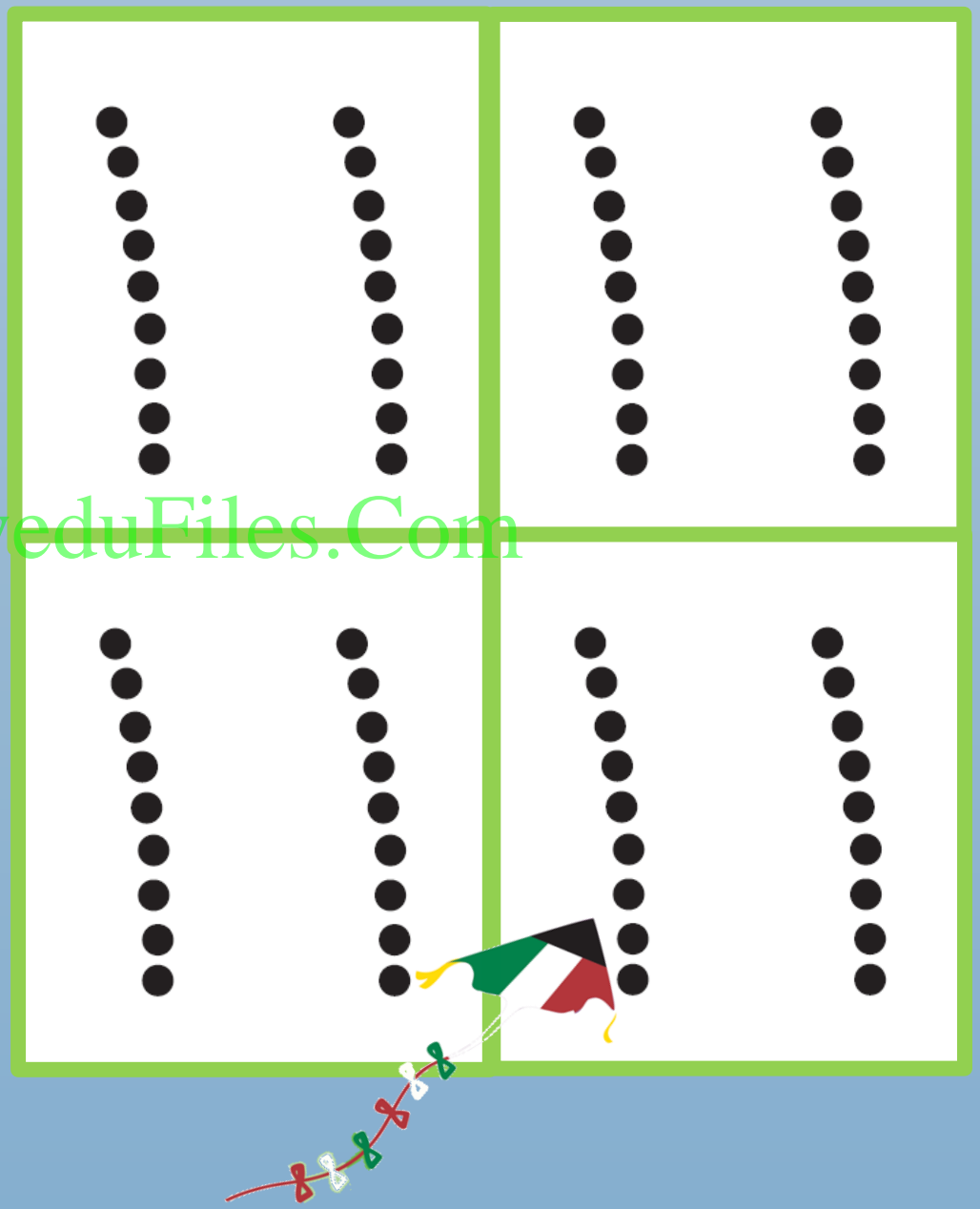

أَحَدَ عَشَرَ

WWW.KweduFiles.Com

أكمل. حدد موقع العدد ١١ على خط الأعداد

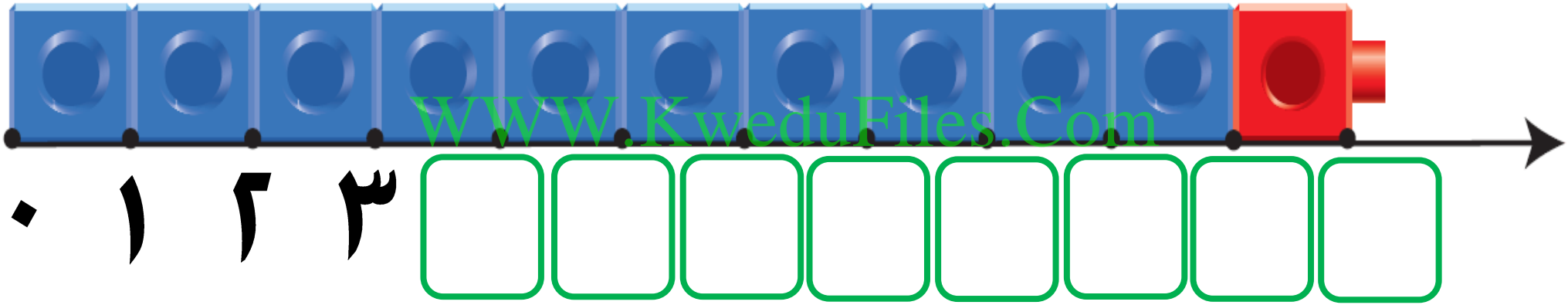

WWW.KweduFiles.Com

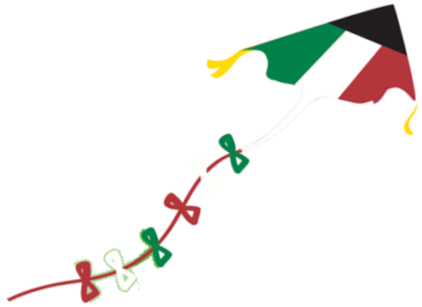

اكتب رمز العدد الممثل

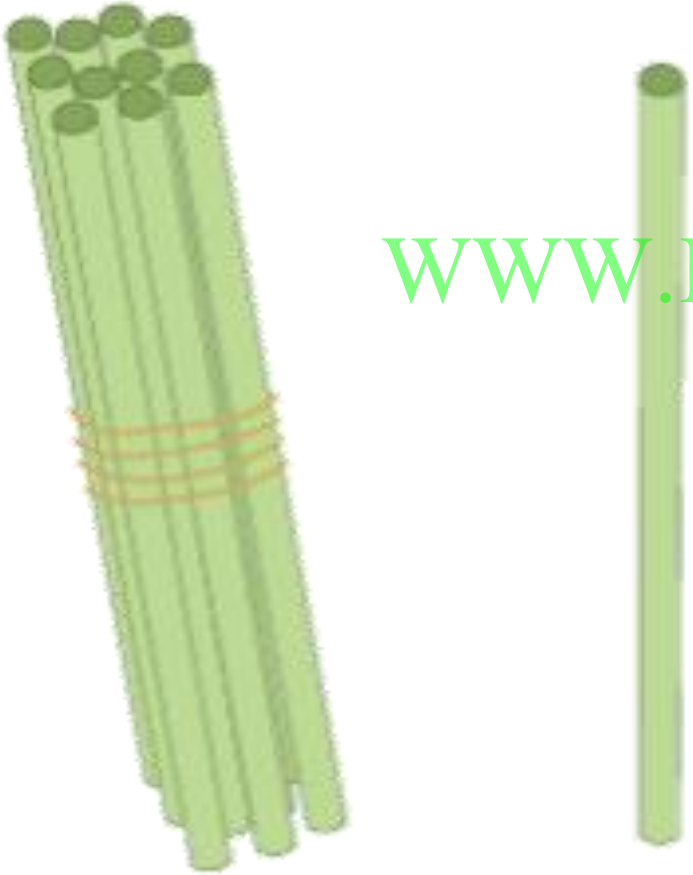

WWW.KweduFiles.Com

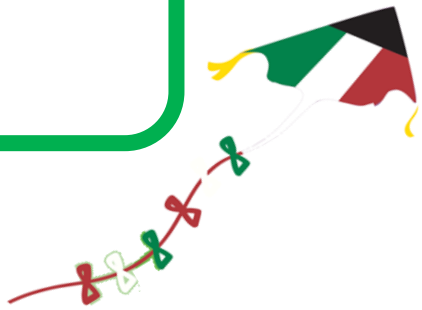

اكتب رمز العدد الممثل

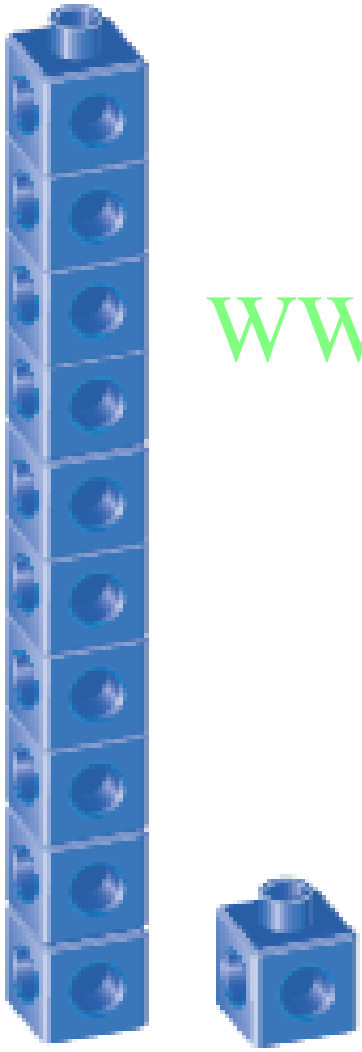

WWW.KweduFiles.Com

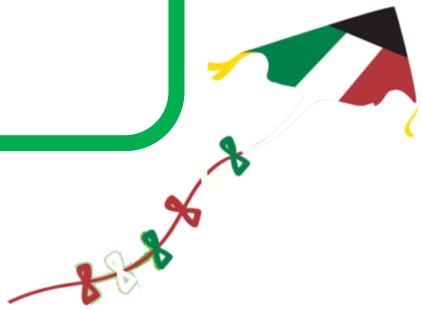

اكتب رمز العدد الممثل

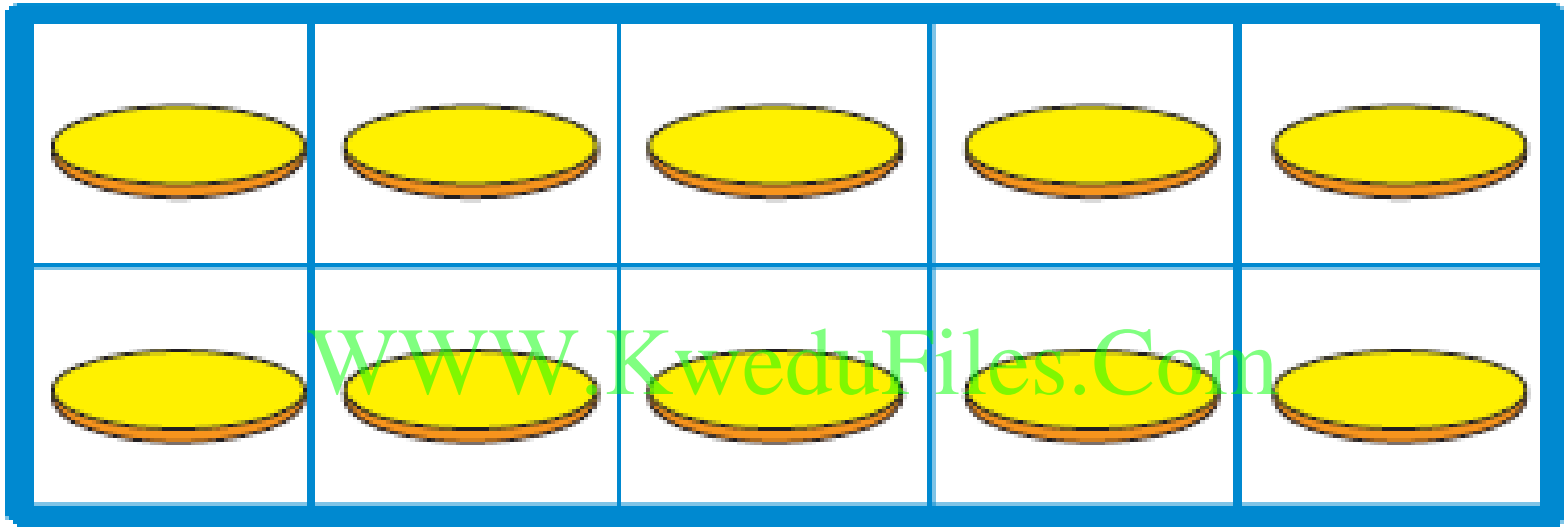

WWW.KweduFiles.Com

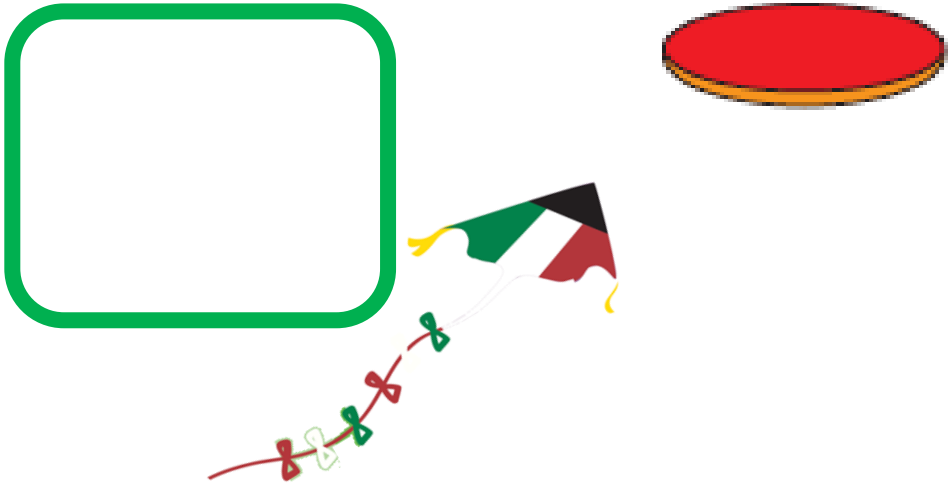

استكمل رسم العناصر بحسب العدد الموضح رمزه

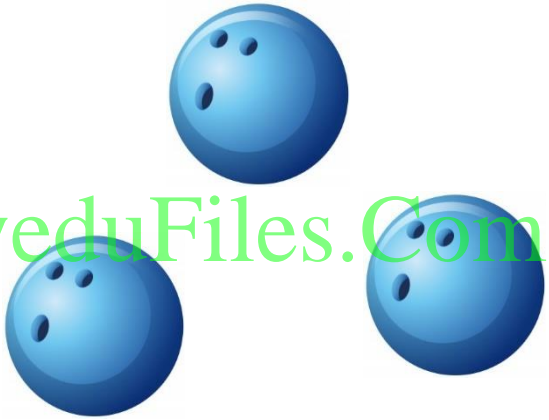

WWW.KweduFiles.Com

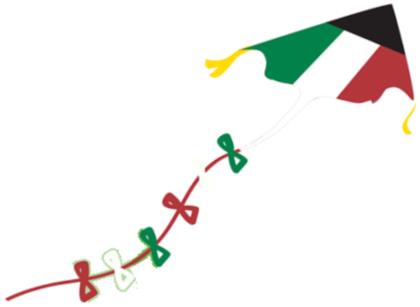

١١

استكمل رسم العناصر بحسب العدد الموضح رمزه

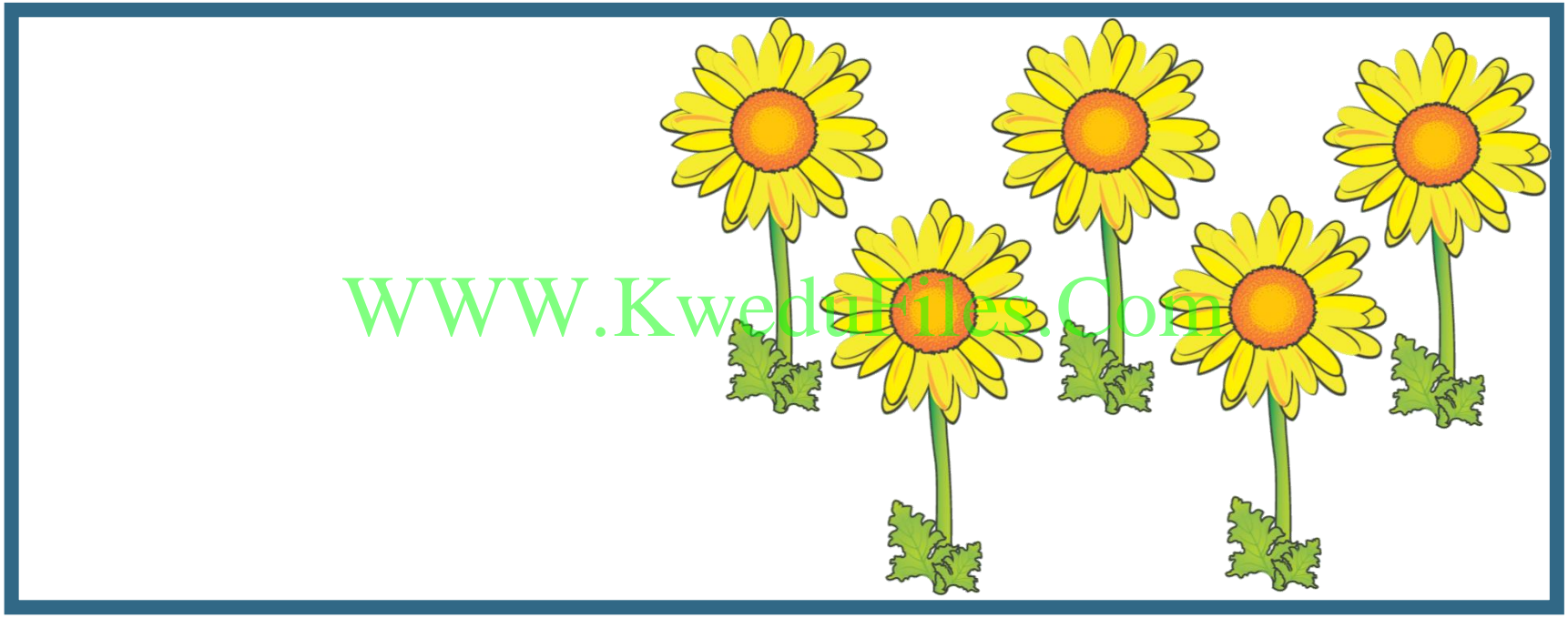

WWW.KweduFiles.Com

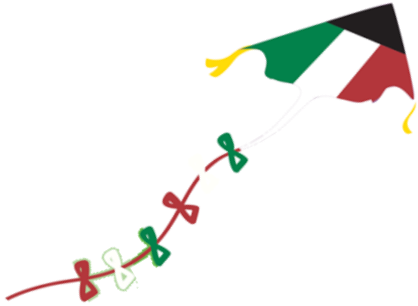

١١

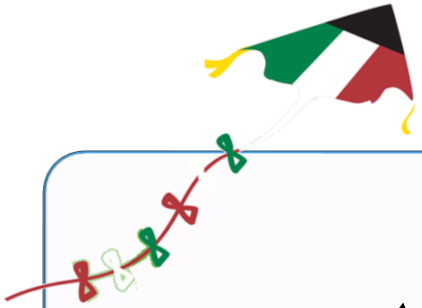

العدد ١٢

WWW.KuwaitFiles.Com

بند (٣-٩)

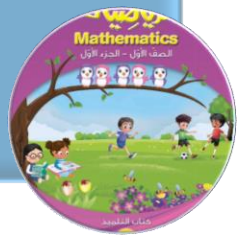

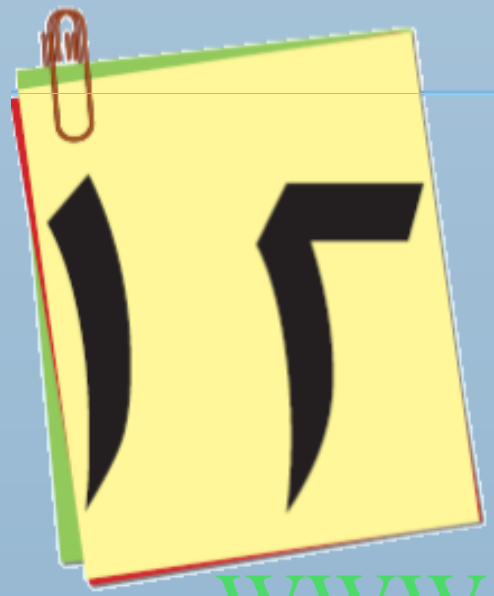

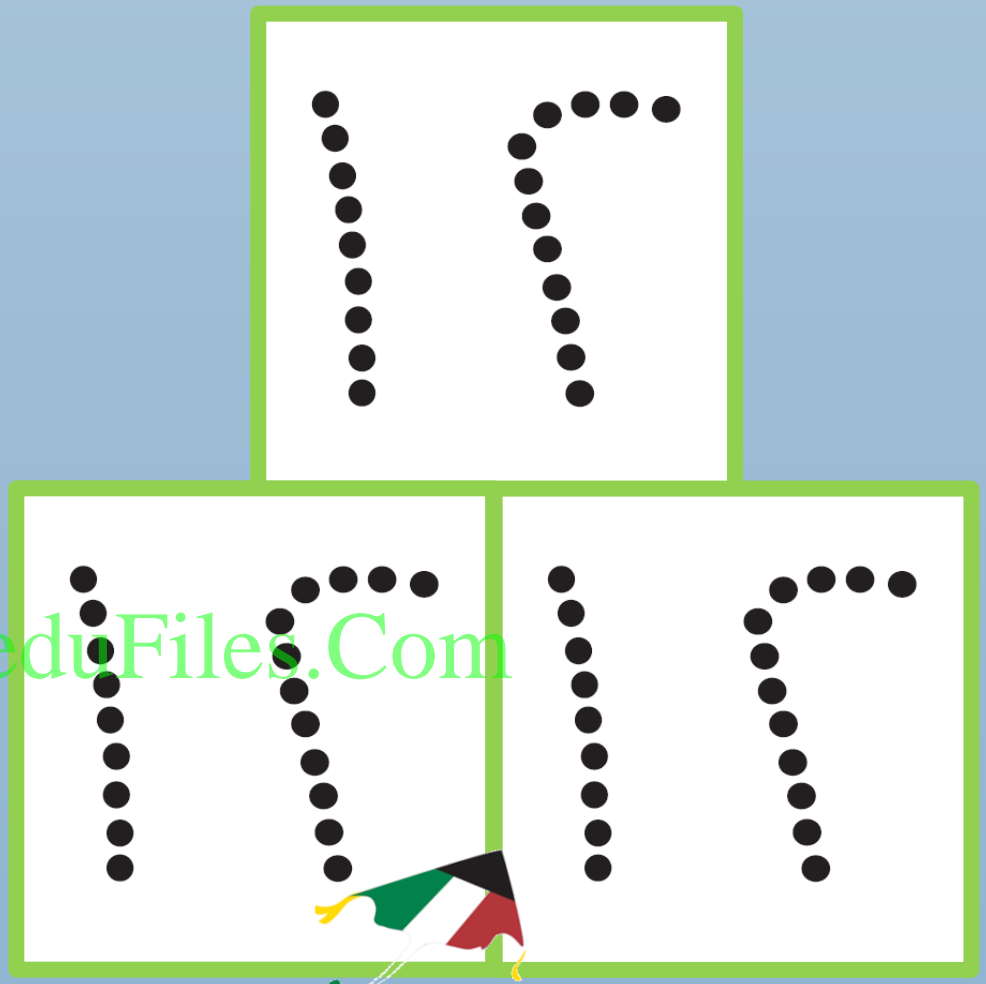

WWW.KweduFiles.Com

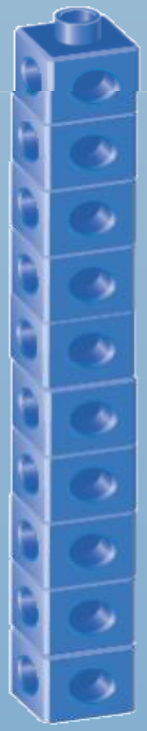

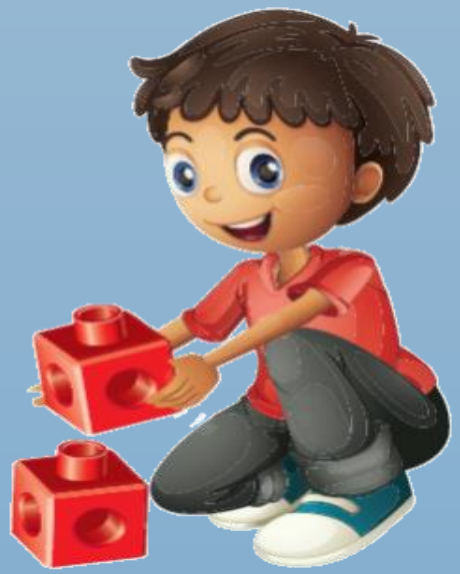

اِثْنا عَشَرَ

أكمل

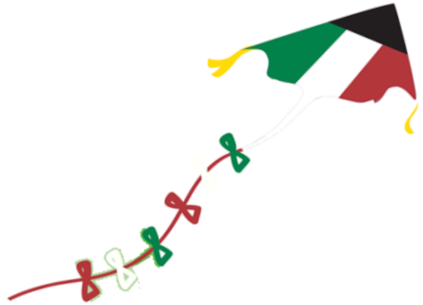

WWW.KweduFiles.Com

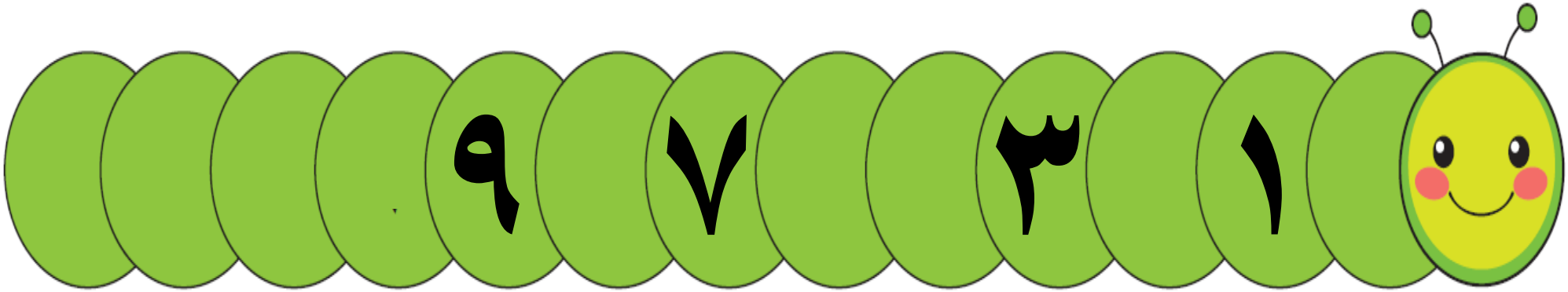

اكتب رمز العدد الممثل

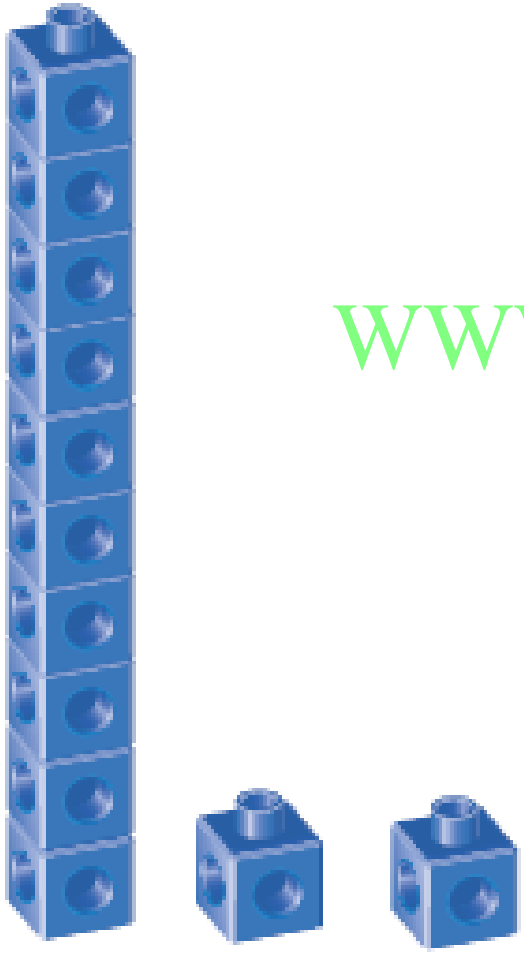

WWW.KweduFiles.Com

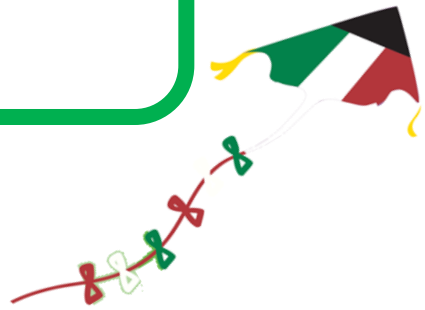

اكتب رمز العدد الممثل

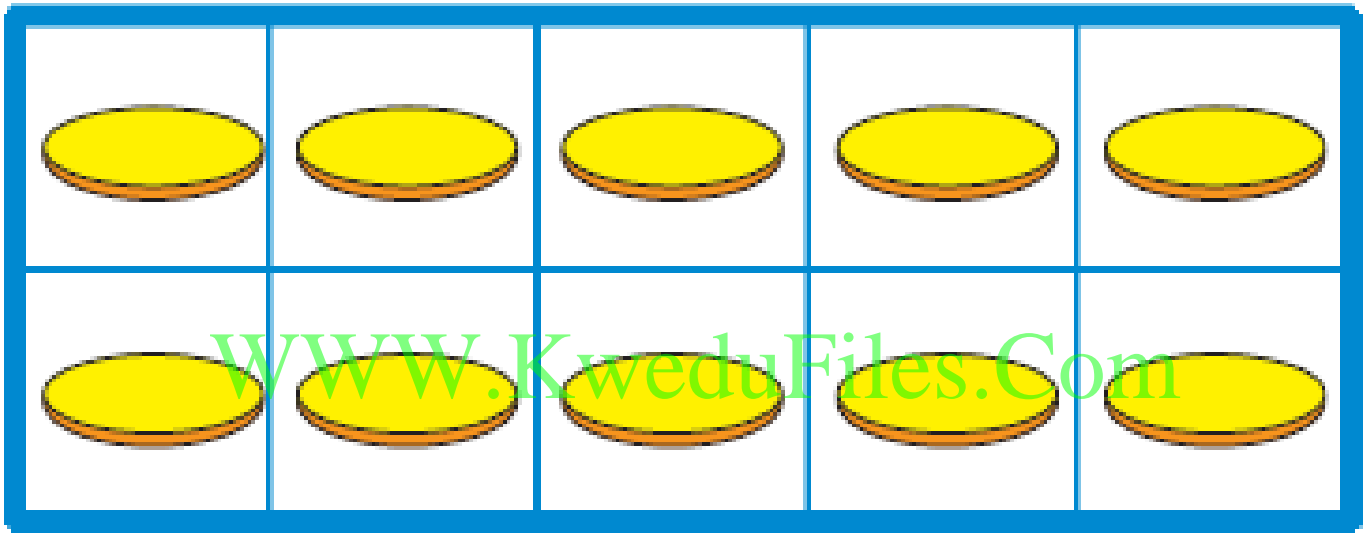

WWW.KweduFiles.Com

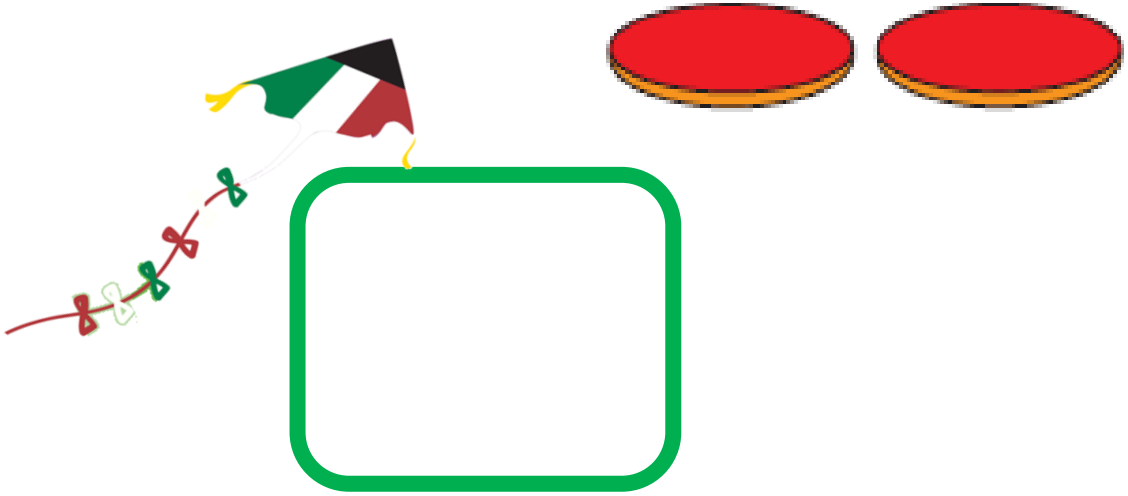

اكتب رمز العدد الممثل

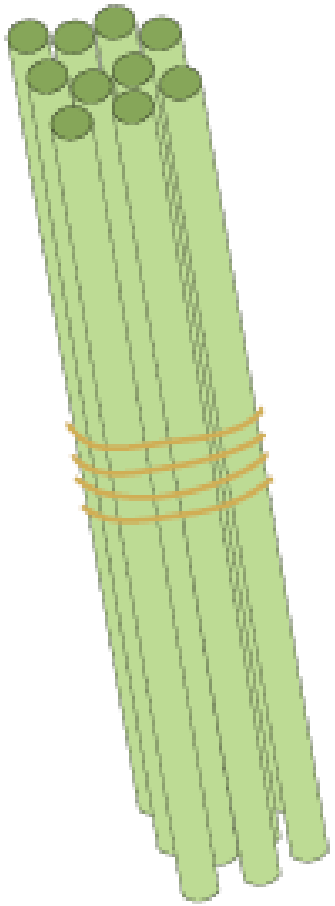

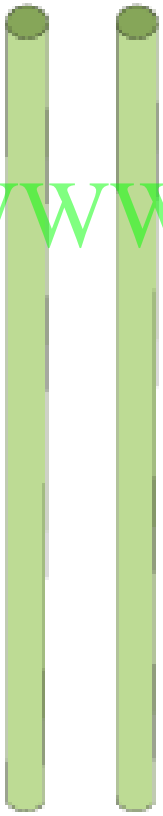

WWW.KweduFiles.Com

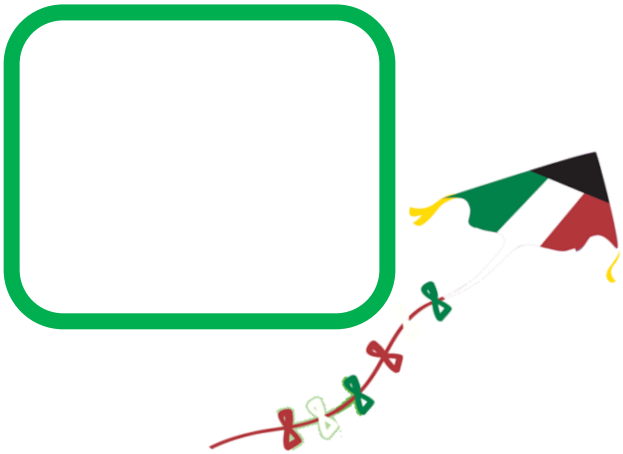

استخدم ● ● لإيجاد طرق مختلفة لتكوين العدد ١٢

WWW.KweduFiles.Com

١٢

٩

١٢

٥

استكمل رسم العناصر بحسب العدد الموضح رمزه

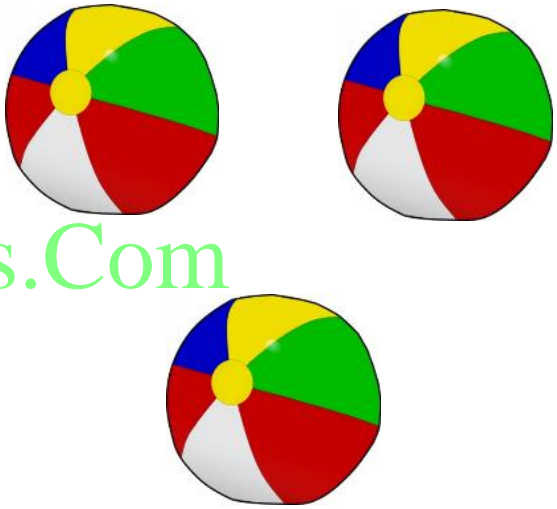

WWW.KweduFiles.Com

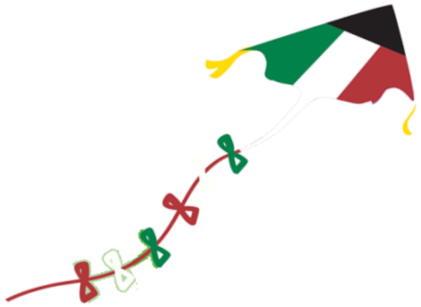

١٢

استكمل رسم العناصر بحسب العدد الموضح رمزه

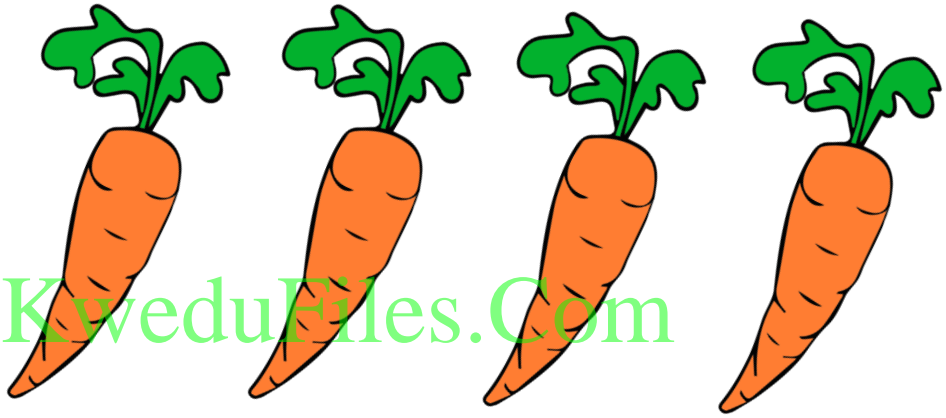

WWW.KweduFiles.Com

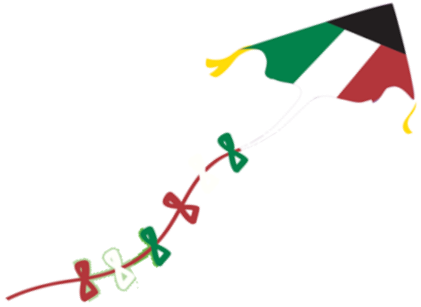

١٢

• مراجعة الوحدة الثالثة

www.KweduFiles.com

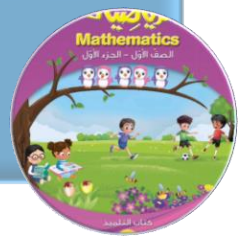

بند (٣-١٠)

عد ثم اكتب رمز العدد

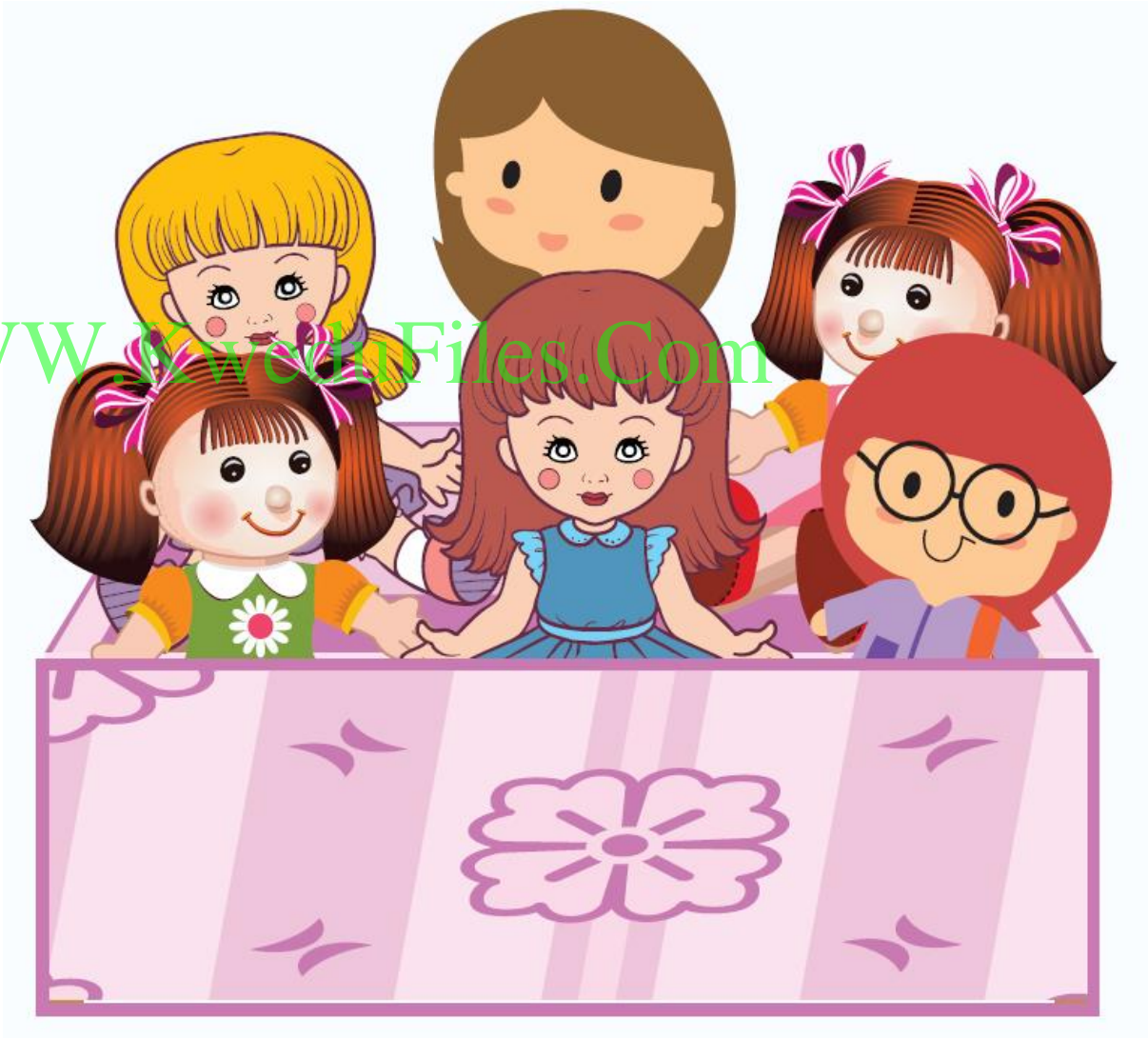

WWW.KweduFiles.Com

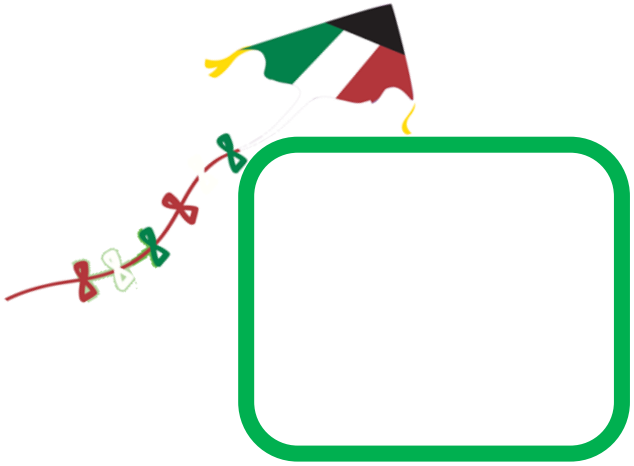

عد ثم اكتب رمز العدد

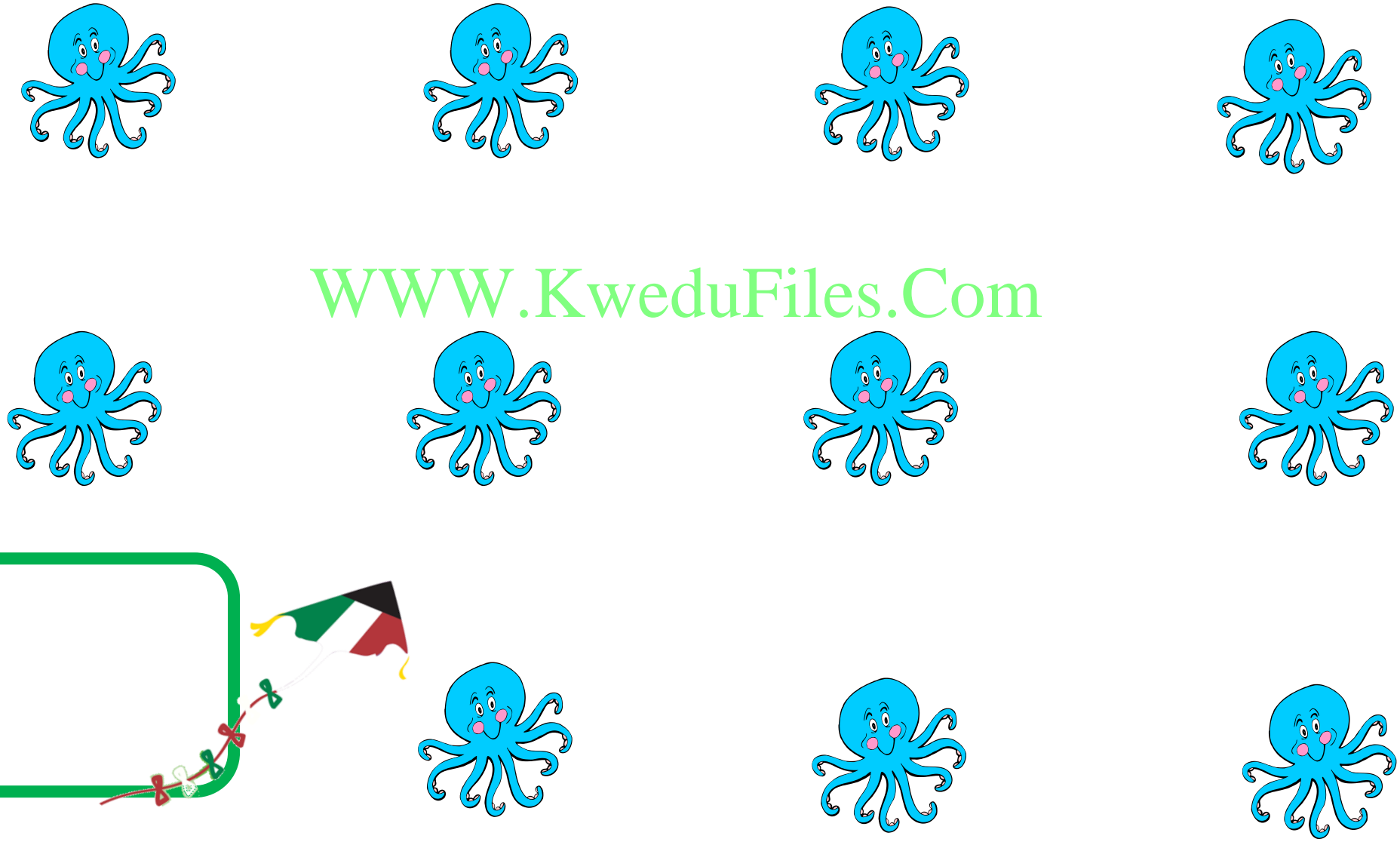

WWW.KweduFiles.Com

حوط رمز العدد المناسب

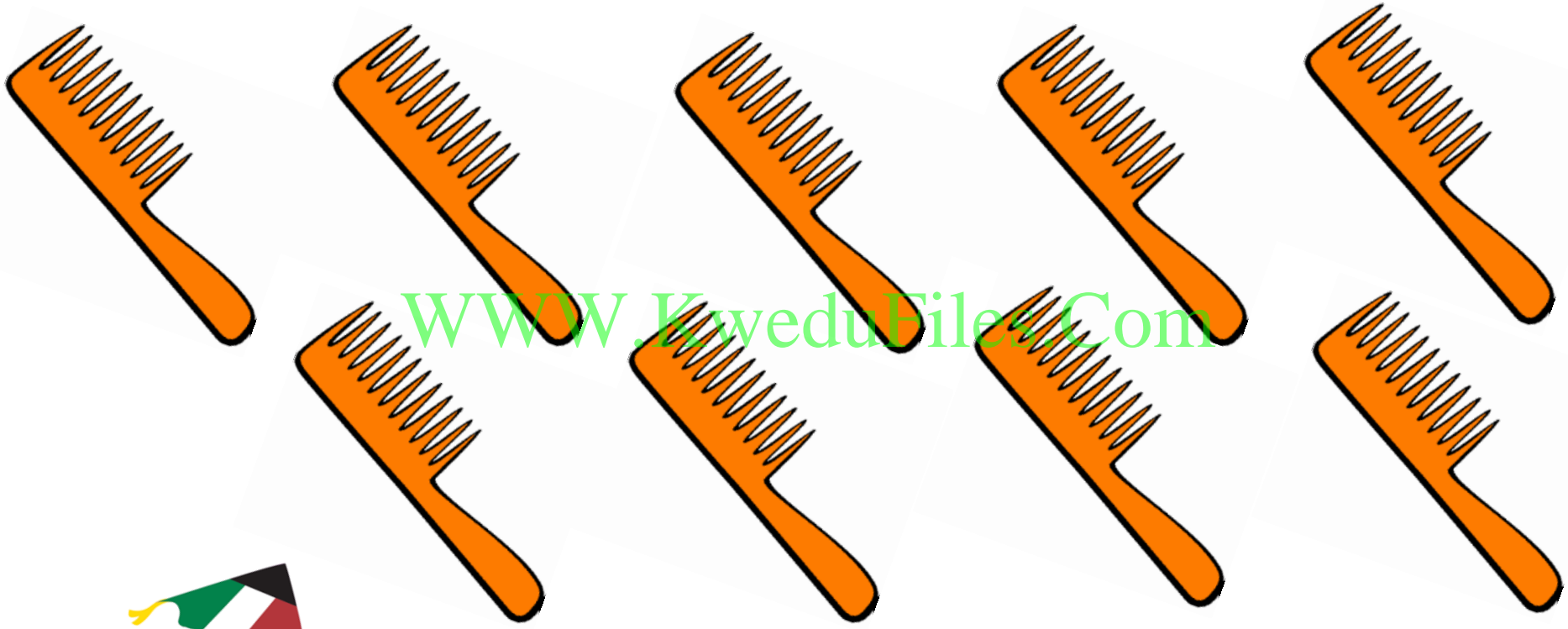

WWW.KweduFiles.Com

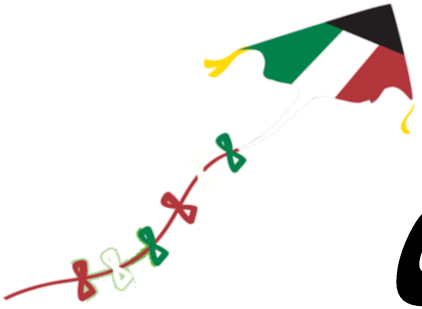

٩ ٨ ٦

حوط رمز العدد المناسب

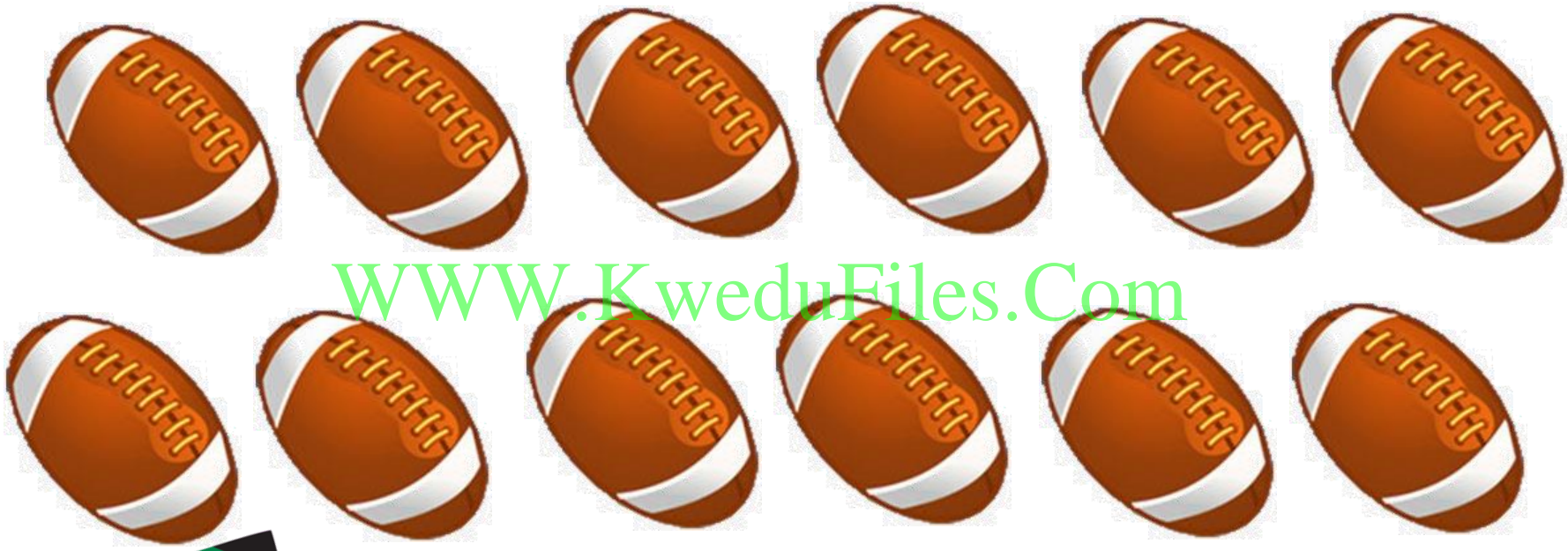

WWW.KweduFiles.Com

١٠ ١١ ١٢

أكمل. حدد موقع الأعداد من ٠ إلى ١٢ على خط الأعداد

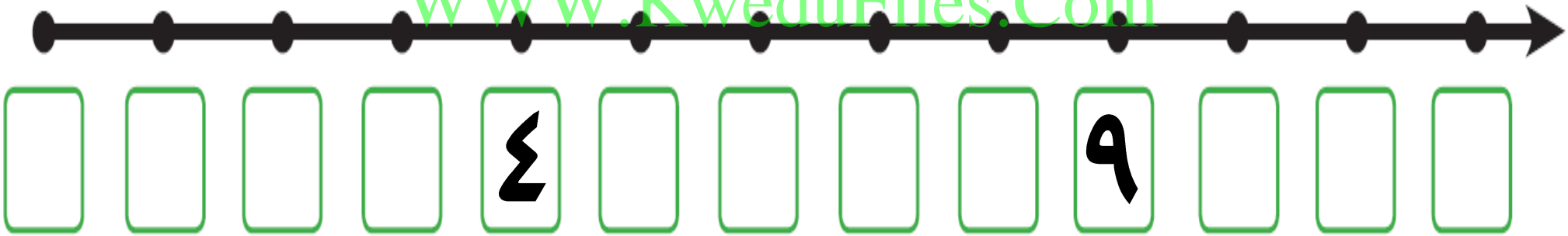

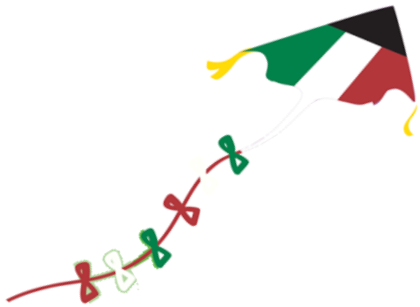

WWW.KweduFiles.Com

استكمل رسم العناصر بحسب العدد الموضح رمزه

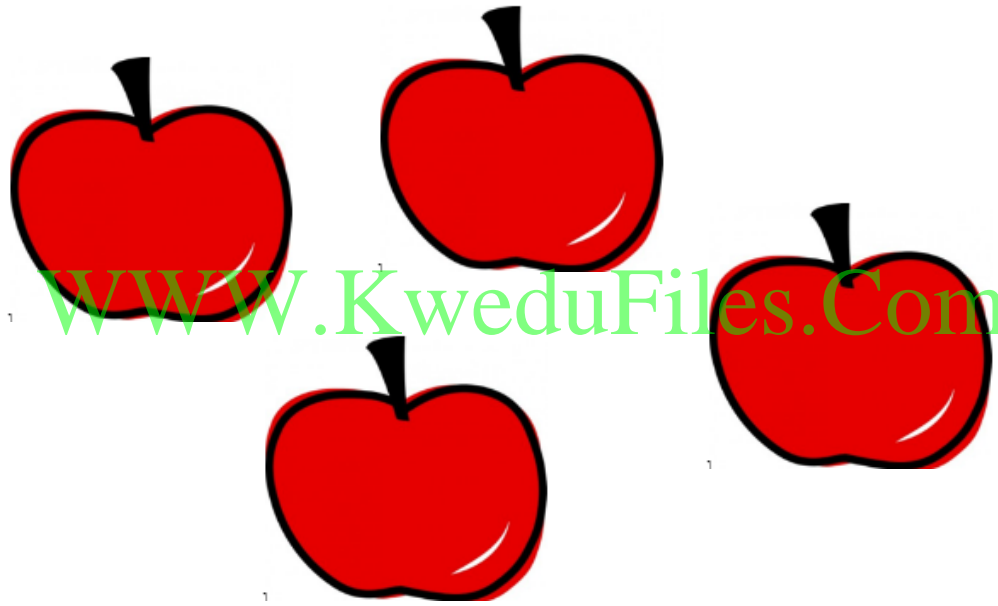

WWW.KweduFiles.Com

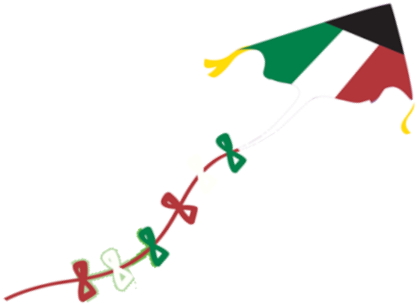

٧

استكمل رسم العناصر بحسب العدد الموضح رمزه

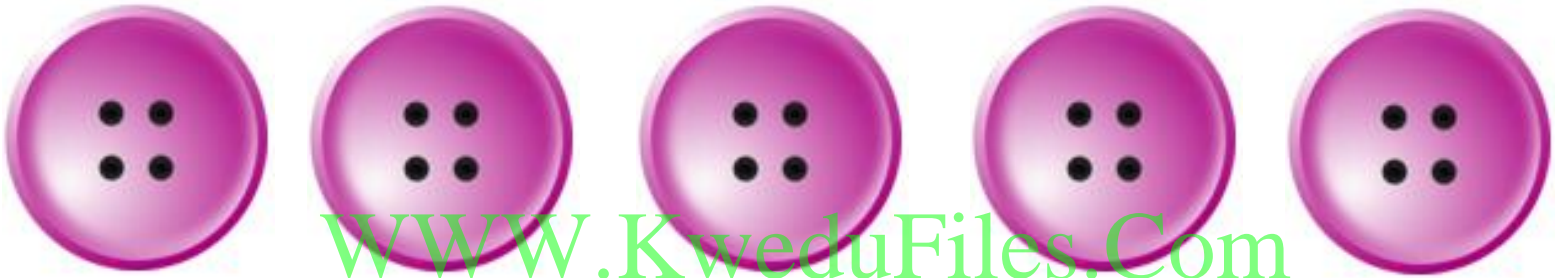

WWW.KweduFiles.Com

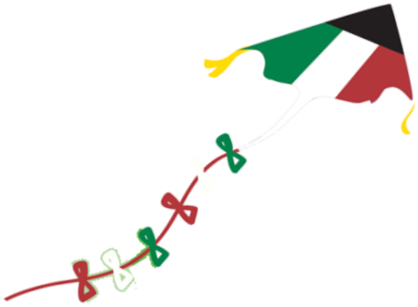

١١

استخدم ● ● لإيجاد طرق لتكوين الأعداد التالية .

WWW.KweduFiles.Com

١٢	١٠	٨

قارن . اكتب رمز العلاقة المناسب < أو > أو =

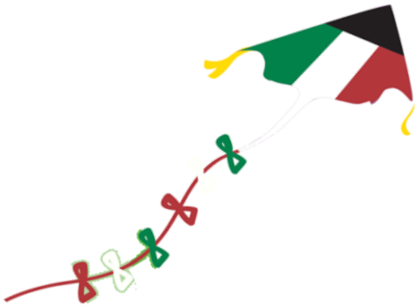

١٠ ○ ١٢

WWW.KweduFiles.Com

٩ ○ ٦